Kindergarten

NTI

Day 21

Day21 Name_____

Ending Sounds Color

Color the objects that ends with that sound

Dd	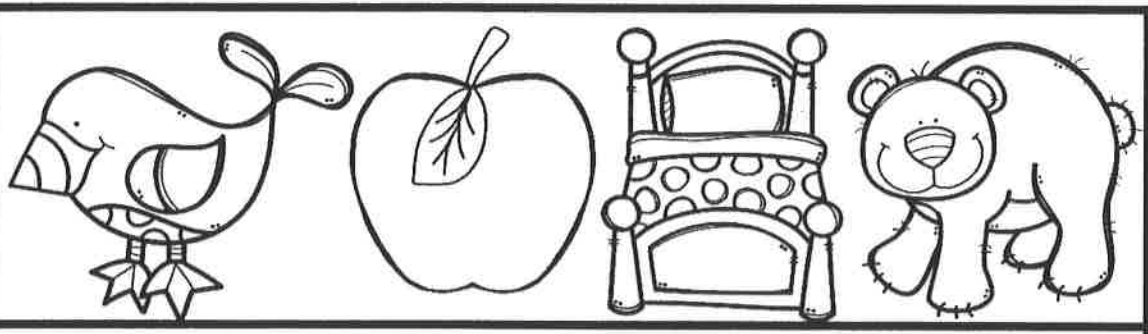
Nn	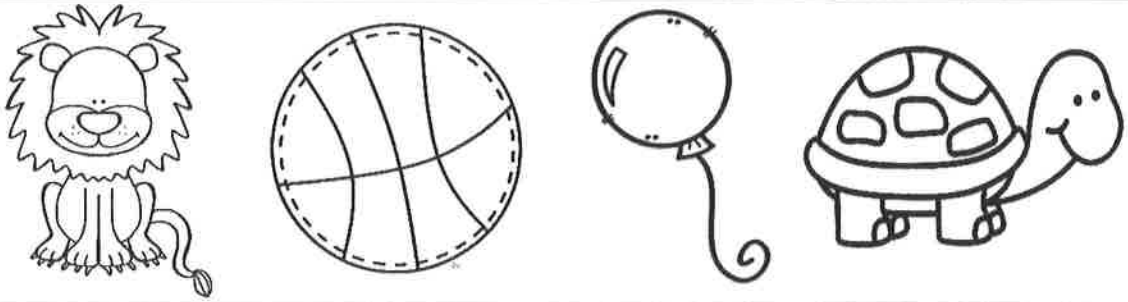
Tt	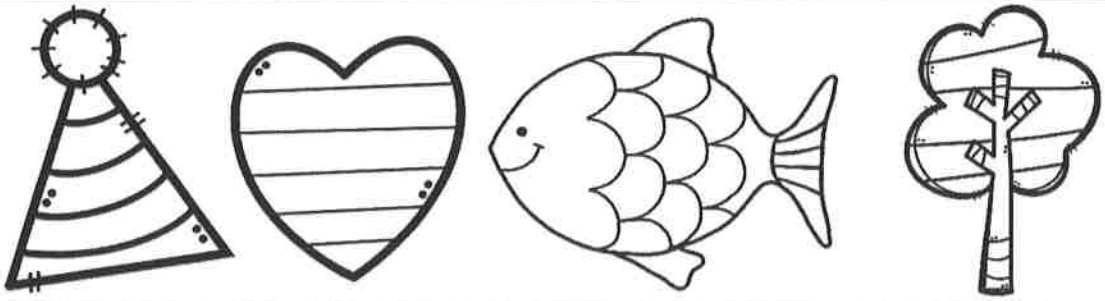
Rr	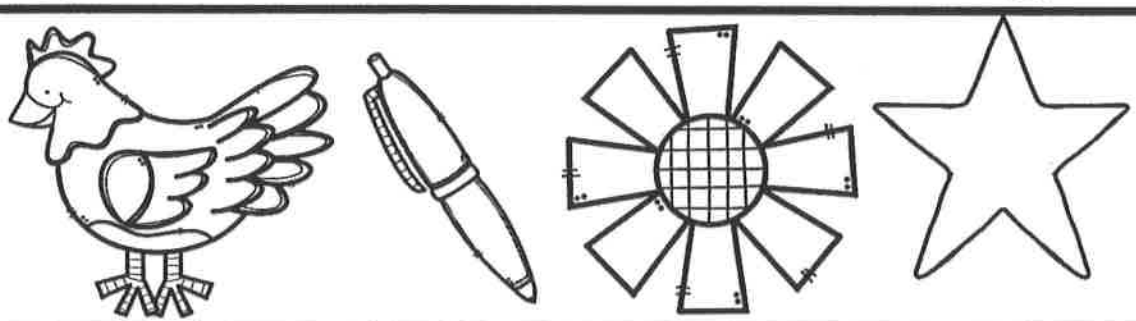
Gg	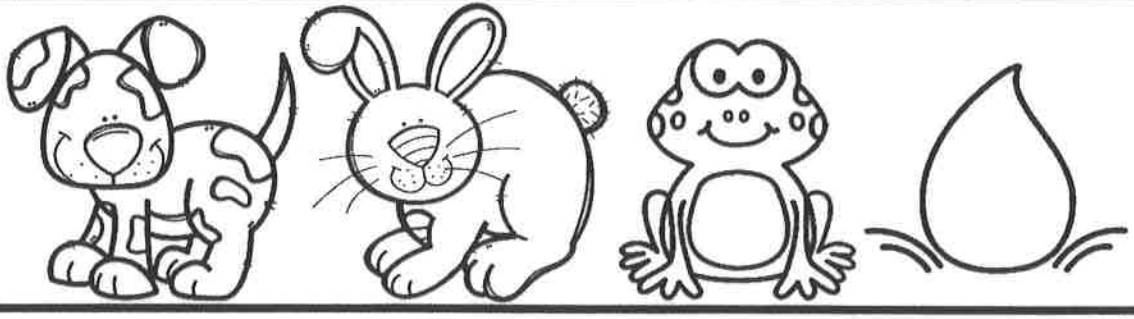

Day 21

Name_____

Ending Sounds Writing

Write the letter that each object ends with

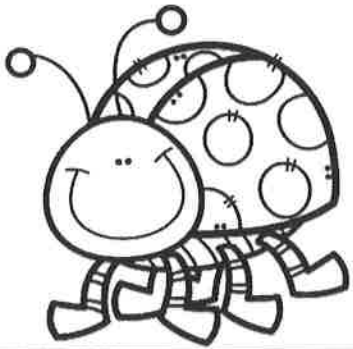

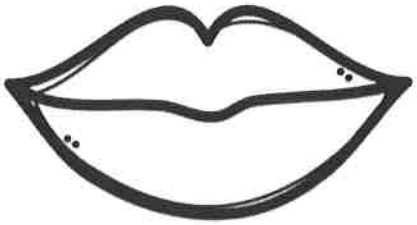

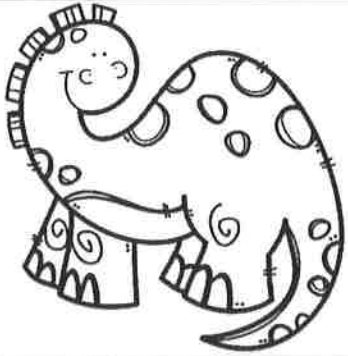

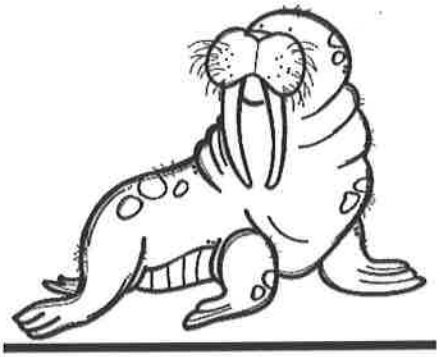

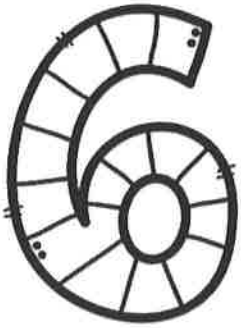

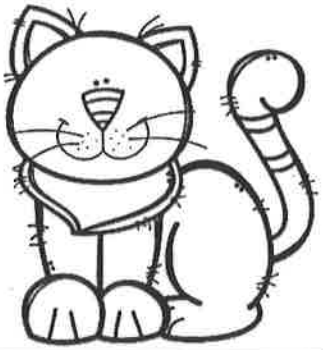

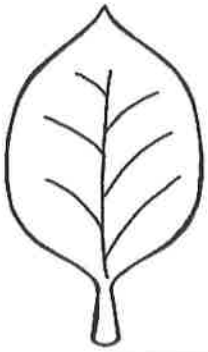

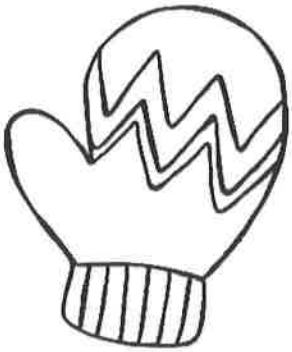

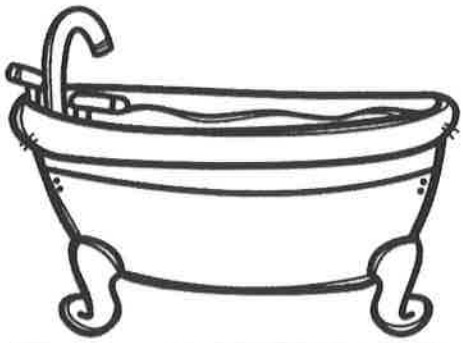

Name:_____ Day 2

Spring Count and Graph!

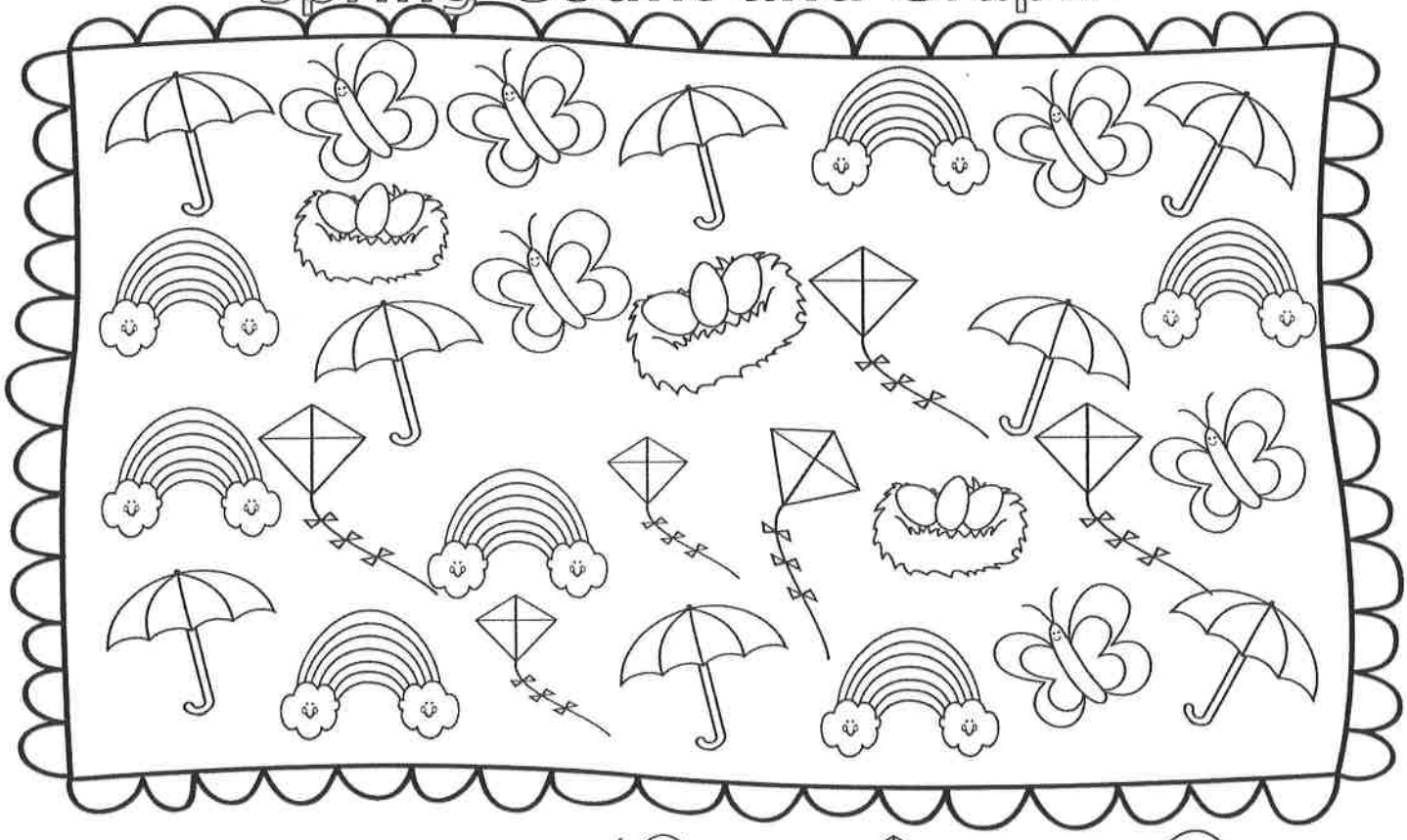

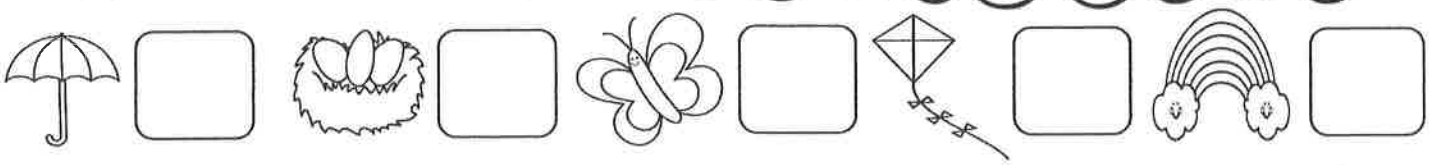

	1	2	3	4	5	6	7	8

copyright 2015 @www.teachingheart.net by Colleen Gallagher - Graphics Copyright—Ink n Little Things

Name: _____ Day 21

Spring Addition Problems

Read the problem. Write a number sentence for the answer. Finish the picture.

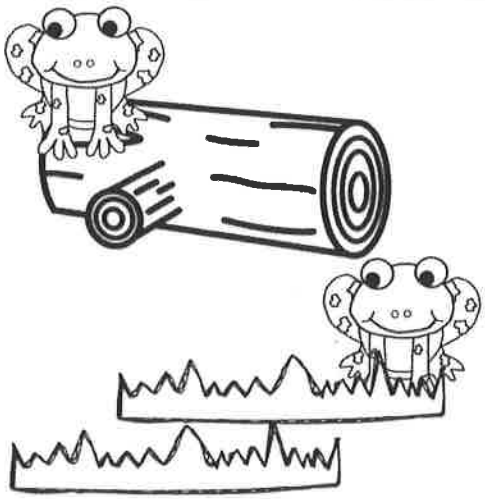

There are two frogs on the log.
There are three frogs on the ground.
How many frogs are there in all?

_____ + _____ = _____

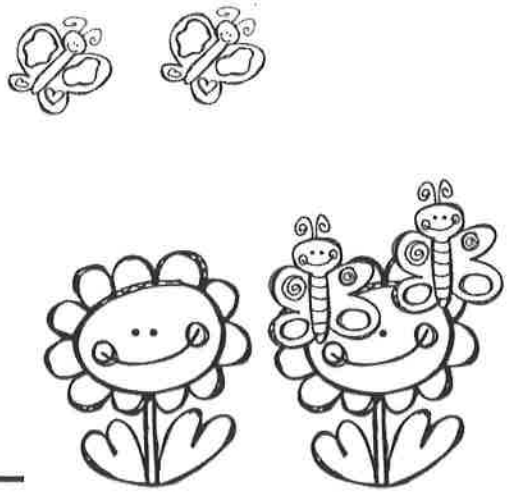

There are four butterflies resting on the flowers.
There are five butterflies flying over the flowers.
How many butterflies are there in all?

_____ + _____ = _____

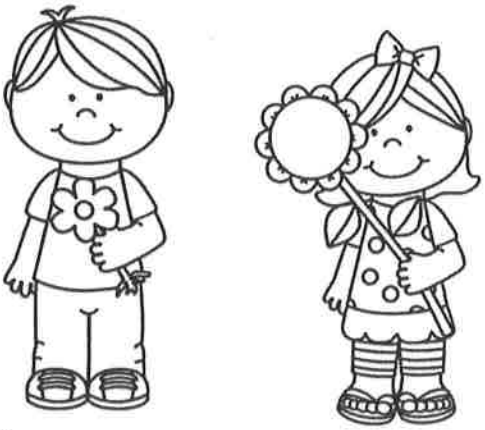

Dan has 2 flowers.
Jane has 5 flower.
How many flowers do they have altogether?

_____ + _____ = _____

Kindergarten

NTI

Day 22

Name:_____ Day 22 Date: _____

Color by Word Family

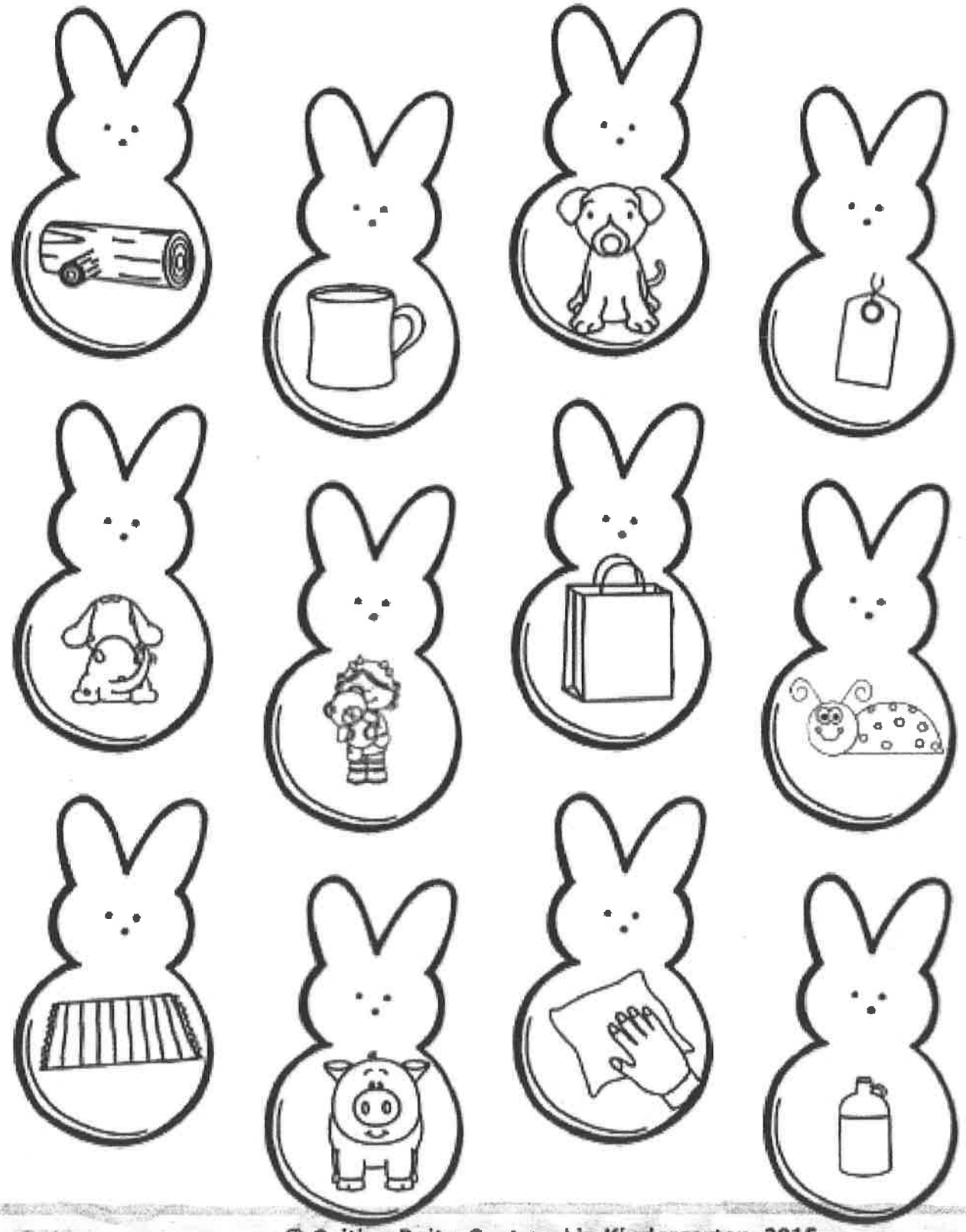

-ag = green

-og = blue

-ug = pink

© Caitlyn Roitz, Centered in Kindergarten, 2015

Name _____ Day 22

Peep Vowels

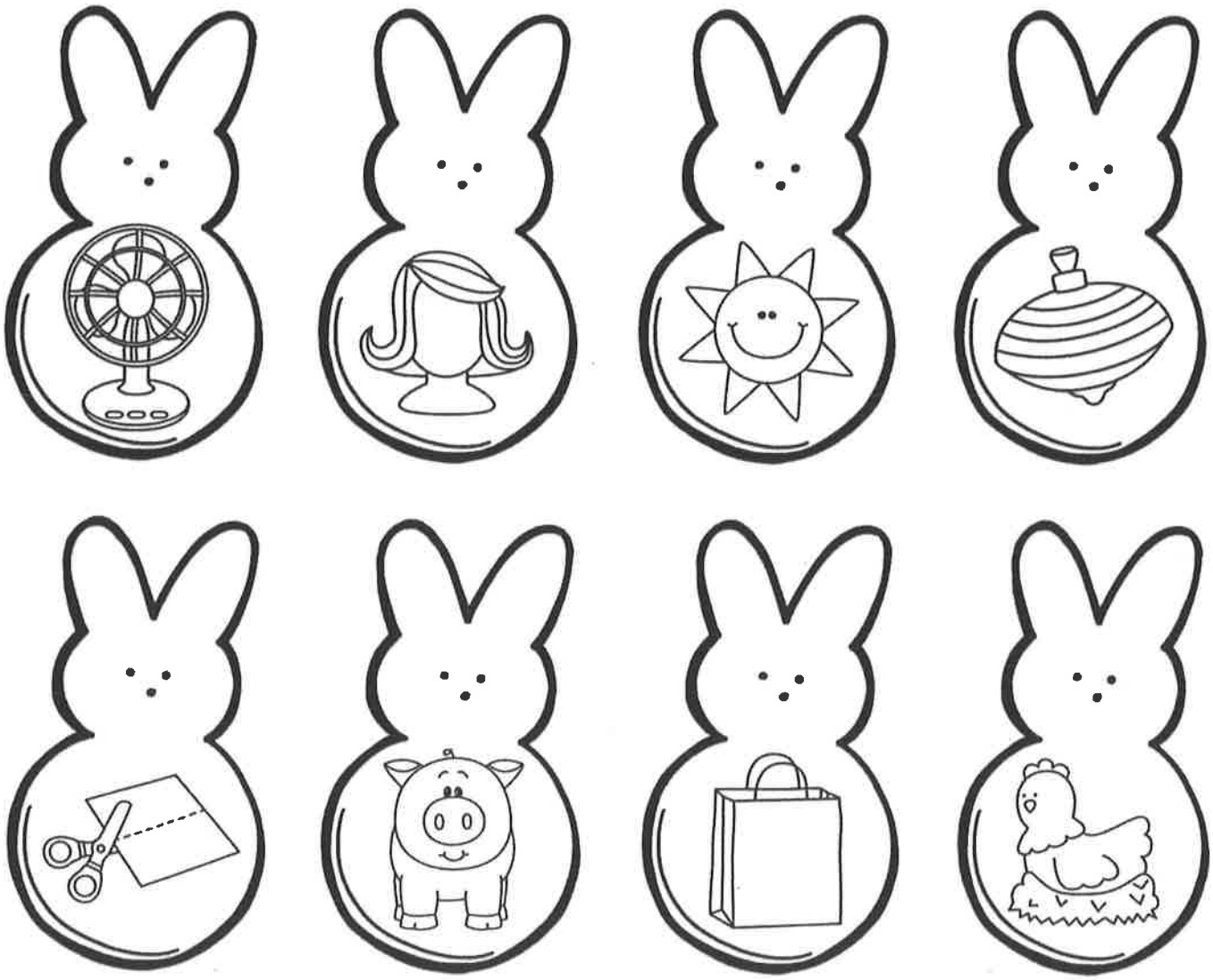

Directions: Color the peeps by their vowel sound.

a- green e- blue i-yellow o-purple u- pink

created by: Kerry Antilla

Day 22

RAINBOW to 10

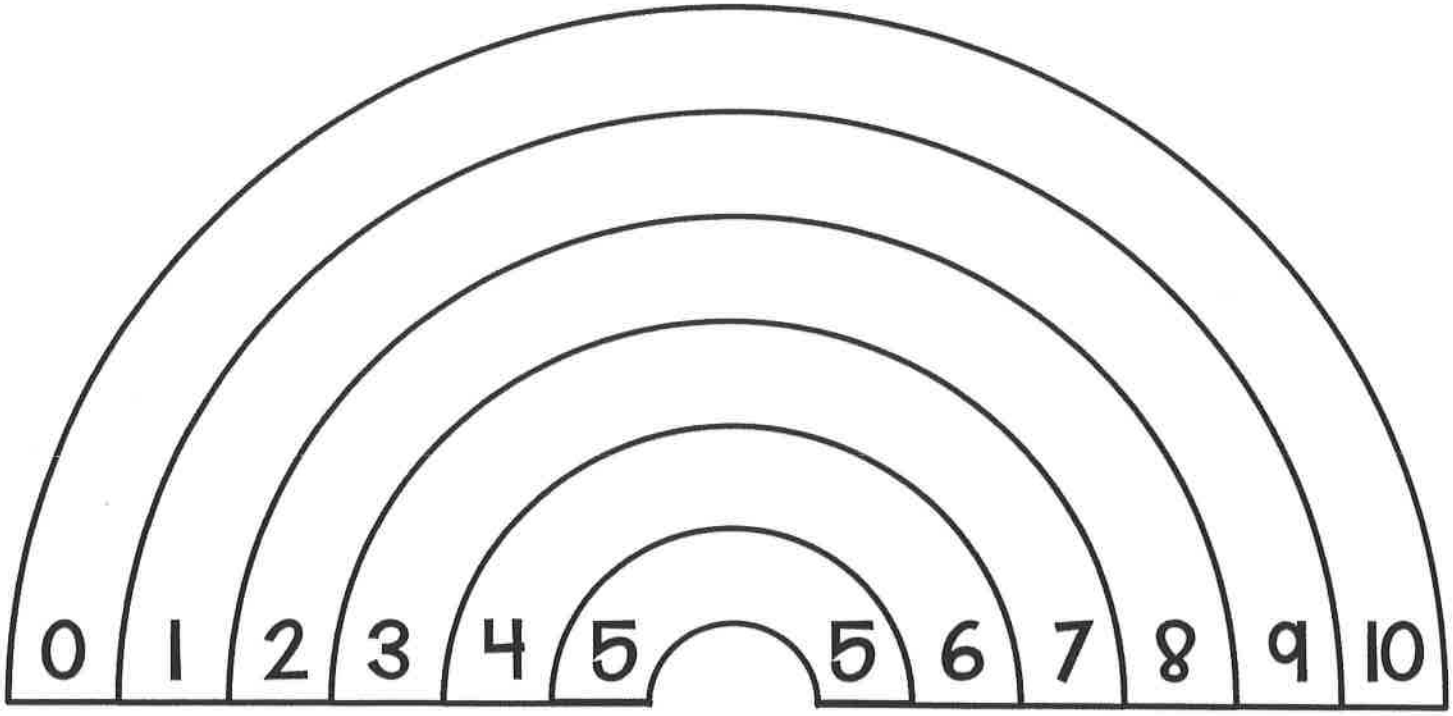

How many ways can you make 10?

___ + ___ = 10	___ + ___ = 10
___ + ___ = 10	___ + ___ = 10
___ + ___ = 10	___ + ___ = 10
___ + ___ = 10	___ + ___ = 10
___ + ___ = 10	___ + ___ = 10
___ + ___ = 10	___ + ___ = 10

© Cupcake 2015

Name _____ Day 22

JUMPING Froggies

10 + ____ = Teen Number

Make the frog hop to the correct teen number from 10.

10 + 3 = _____

10 11 12 13 14 15 16 17 18 19 20

10 + 7 = _____

10 11 12 13 14 15 16 17 18 19 20

10 + 4 = _____

10 11 12 13 14 15 16 17 18 19 20

10 + 1 = _____

10 11 12 13 14 15 16 17 18 19 20

10 + 6 = _____

10 11 12 13 14 15 16 17 18 19 20

10 + 9 = _____

10 11 12 13 14 15 16 17 18 19 20

10 + 5 = _____

10 11 12 13 14 15 16 17 18 19 20

10 + 0 = _____

10 11 12 13 14 15 16 17 18 19 20

10 + 2 = _____

10 11 12 13 14 15 16 17 18 19 20

10 + 8 = _____

10 11 12 13 14 15 16 17 18 19 20

Name: _____

I Can Identify Plant Parts

Directions: Read the passage and answer the question. Use the word bank for ideas.

☑ check boxes when finished

☐ READ

☐ WRITE

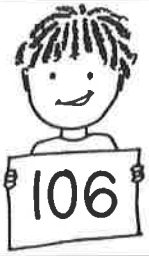

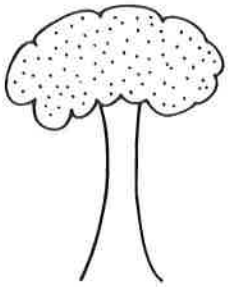

Plants grow in soil. Plants have roots, a stem, and leaves. Some plants have flowers and fruit.

What plants did you see today?

_____

_____

_____

_____

_____

_____

_____

_____

_____

_____

_____

_____

Word bank:

grass flower tree plant

© Melanie Ellsworth | Science Doodles 2015

Kindergarten

NTI

Day 23

Name_____ Day 23

Spring Animals

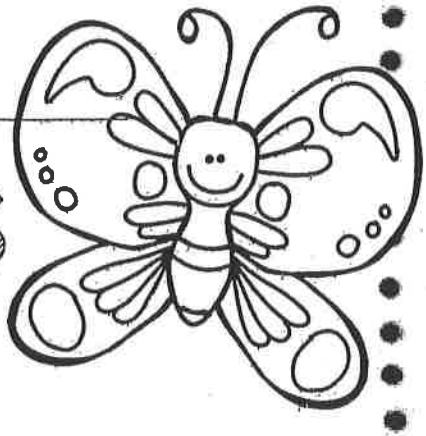

Comprehension

Read the story. Answer the questions at the bottom.

The frog jumps. 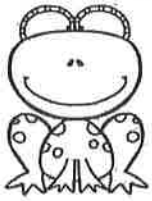

The bird chirps. 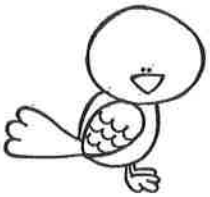

The bee buzzes. 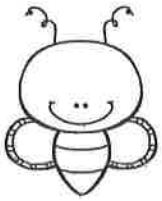

The ladybug flies. 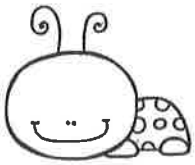

1. What does the frog do? _____

2. What does the bird do? _____

Keepingmykiddobusy.com

Name: _____ Day 23

Read it, **Fix** it **and** Write it!

Directions: Rewrite each sentence correctly. Begin each sentence with a capital letter and add punctuation.

Books

1. i like to read

2. i can read well

3. i have a new book

4. it is from my mom

5. do you like to read

☐ I used capital letters.

☐ I used spaces.

☐ I used punctuation.

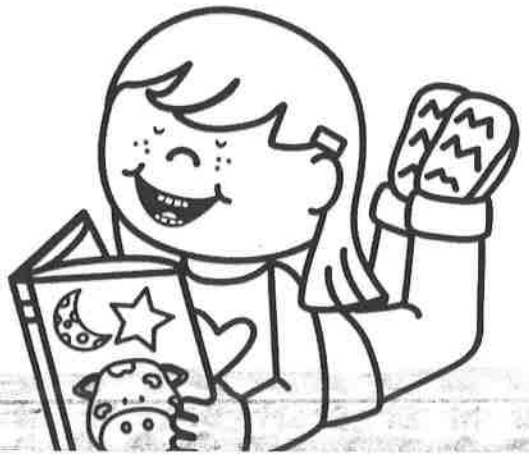

Teaching BillFizzCend 2016

Name _____ Day 23 _____

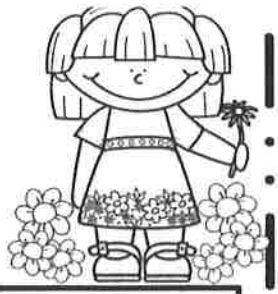

Subtract. Use the pictures for help.

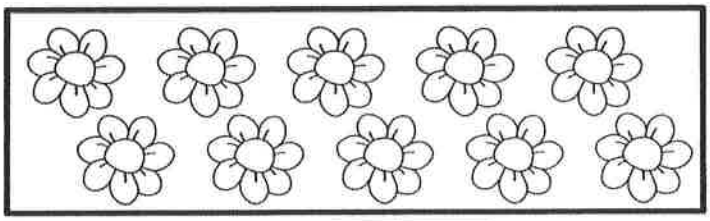

10 − 3 = ☐

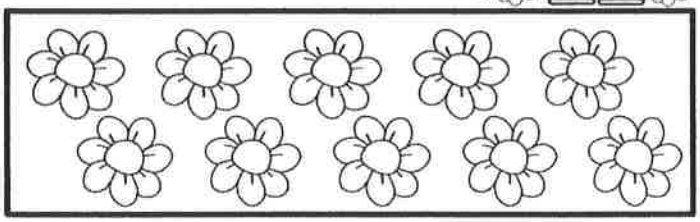

10 − 7 = ☐

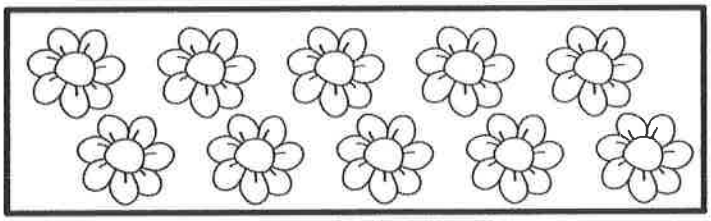

10 − 8 = ☐

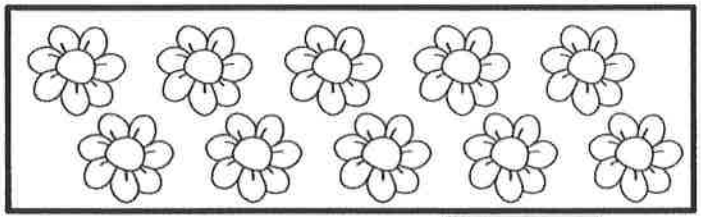

10 − 5 = ☐

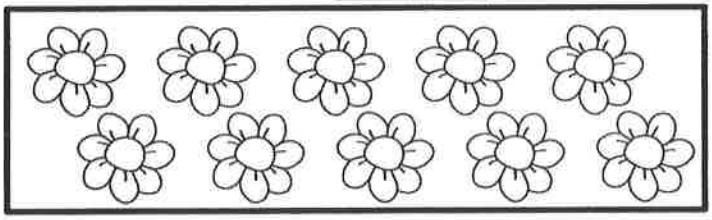

10 − 6 = ☐

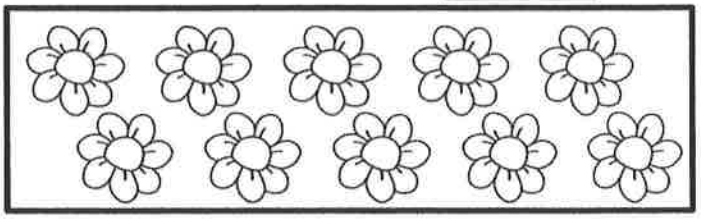

10 − 1 = ☐

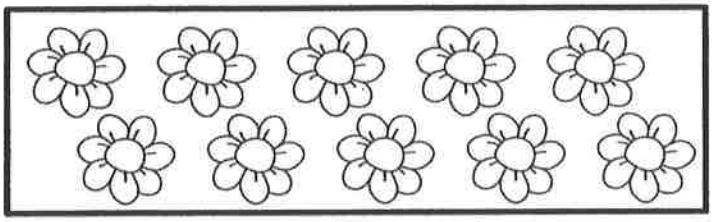

10 − 9 = ☐

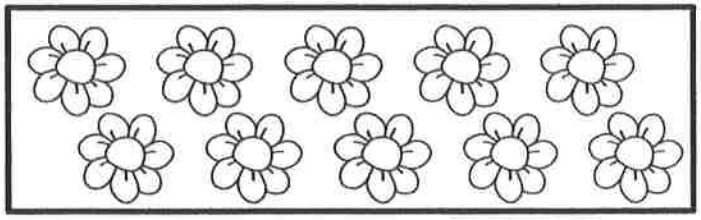

10 − 2 = ☐

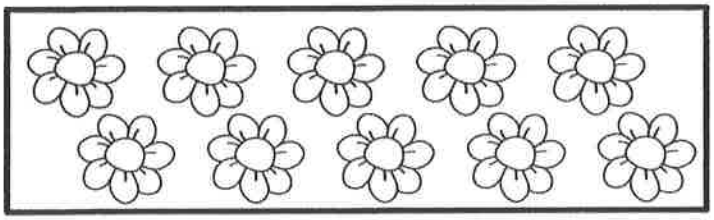

10 − 4 = ☐

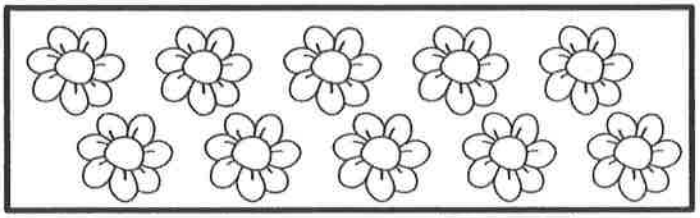

10 − 0 = ☐

Count By 2

Name_____ Day 23

BUNNY EARS

Count the ears by 2s. Write the numbers. Color.

2 _____ _____ _____ _____ _____

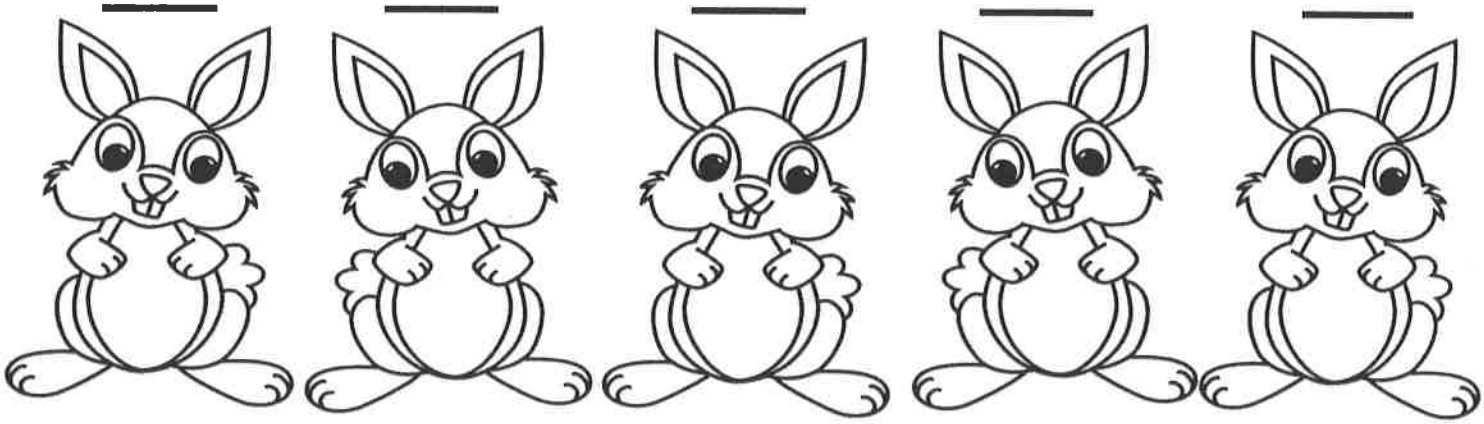

_____ _____ _____ _____ _____

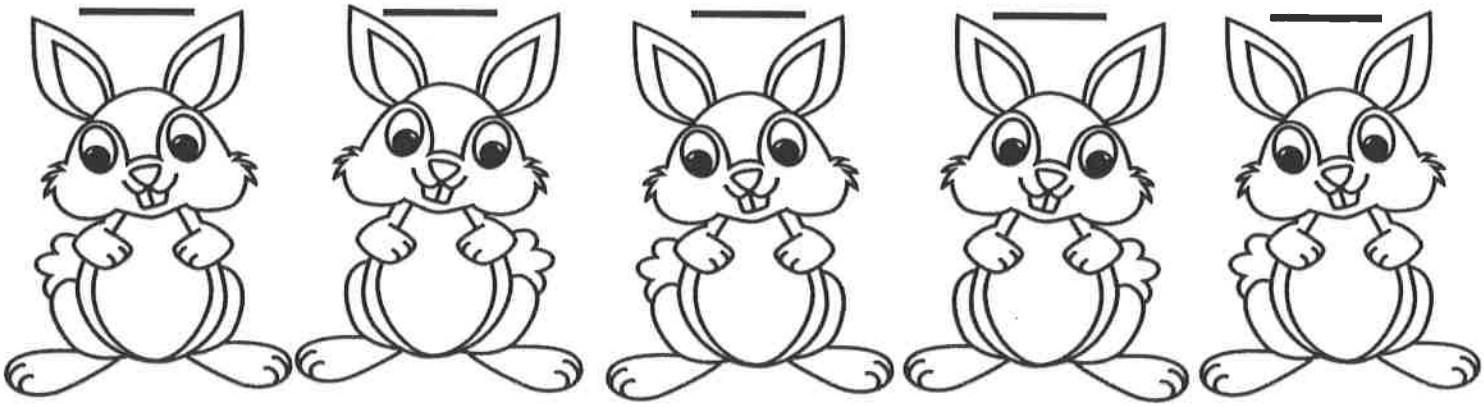

_____ _____ _____ _____ _____

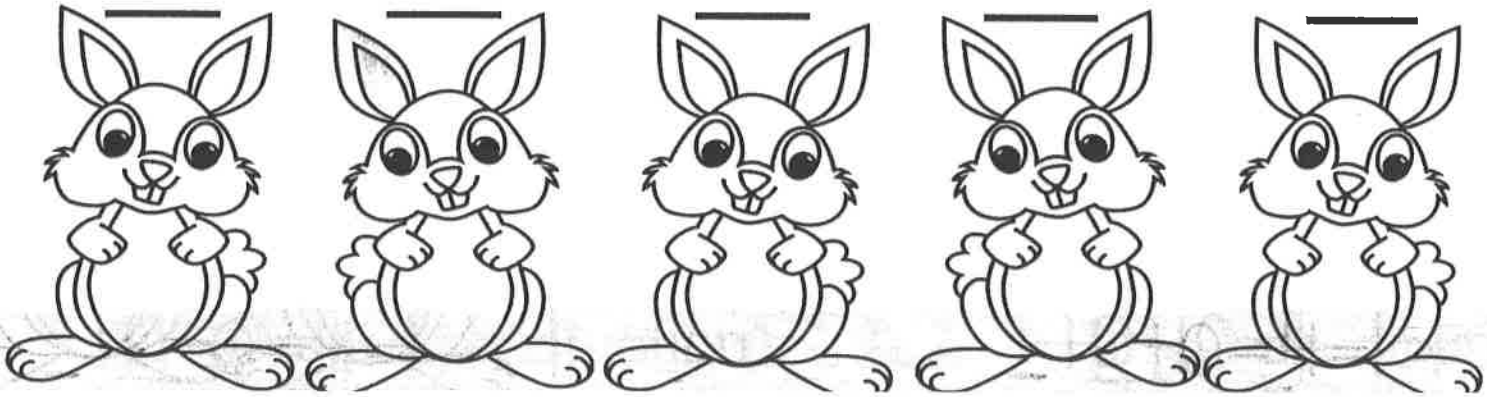

Day 15

Name: _____

I Can Recycle

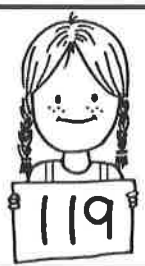

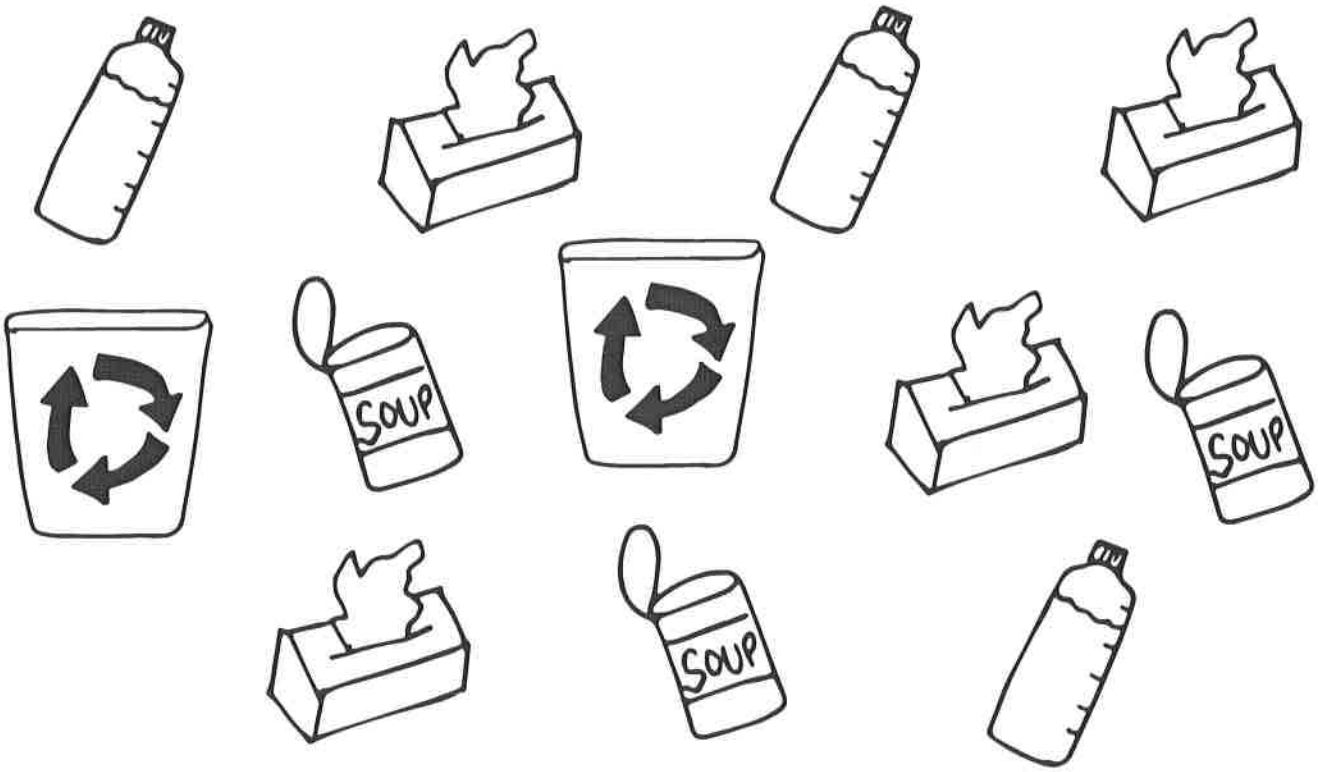

Directions: Look at the pictures below in the graph. Find the pictures in the box and shade how many there are in the graph. Write the number in the box.

☑ check boxes when finished

- ☐ FIND
- ☐ COUNT
- ☐ GRAPH
- ☐ COLOR

© Melanie Ellsworth | Science Doodles 2015

						HOW MANY?
						HOW MANY?
						HOW MANY?
						HOW MANY?

Kindergarten

NTI

Day 24

©Mrs. Vanessa Wong 2014

Name: _____ Day 24

Spring Syllables

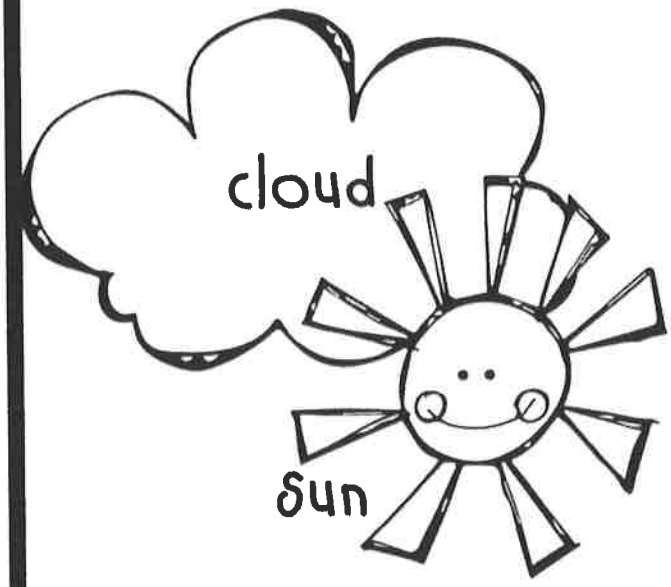

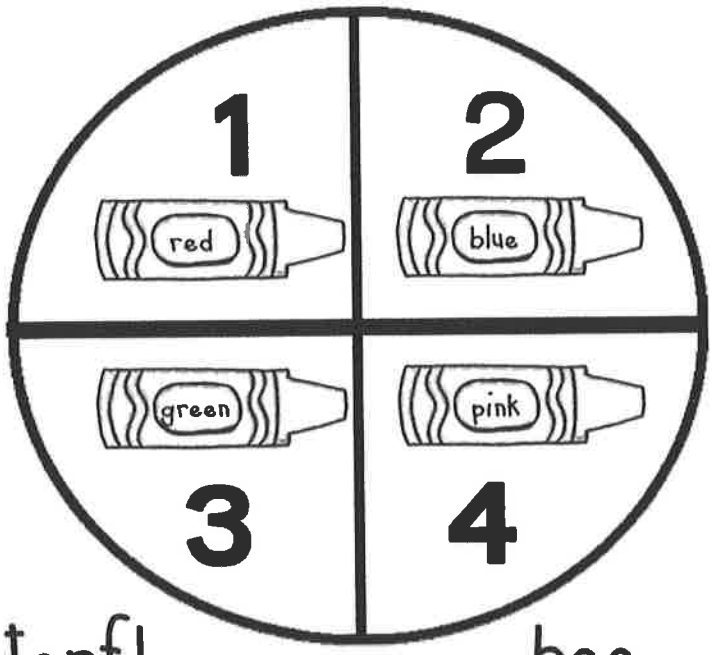

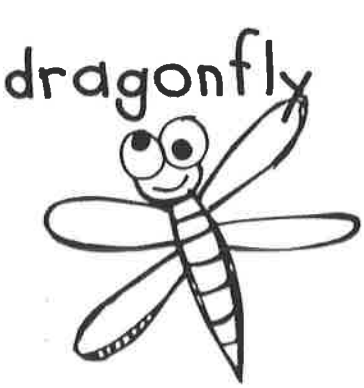

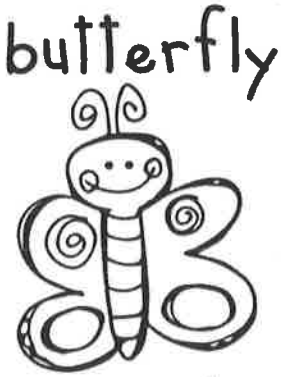

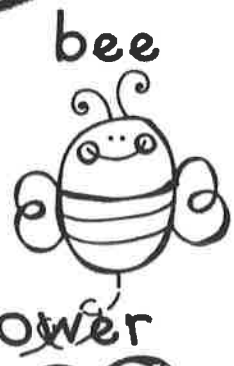

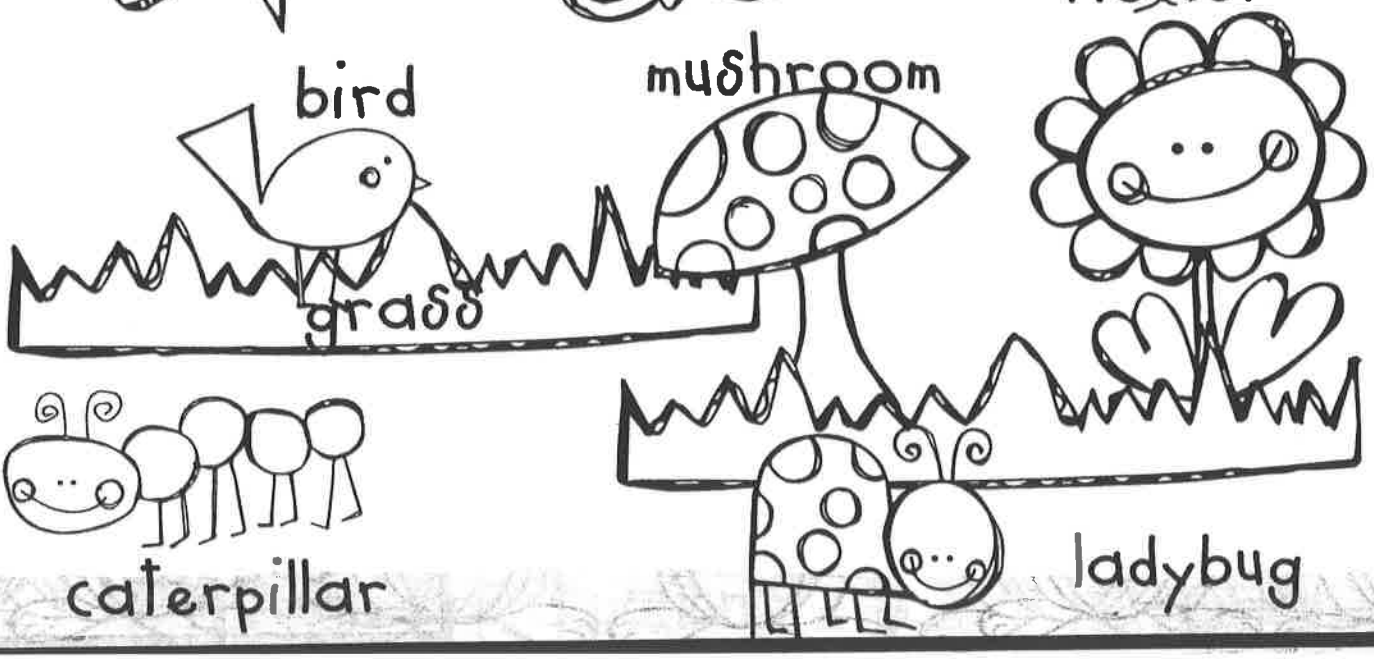

Spin a number. Find and color the picture with the same number of syllables.

©Mrs. Vanessa Wong 2014

Name: _____ Day 24

Spring digraph

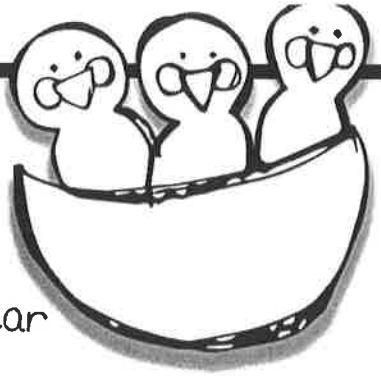

Say the word of each picture, color the digraph you hear at the beginning of the word. Color the picture

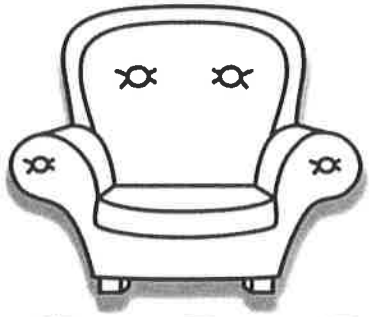 ch wh sh	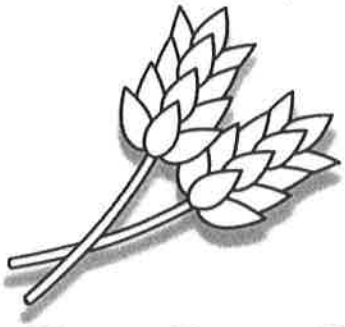 ch wh sh	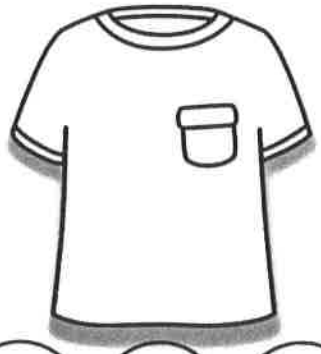 ch wh sh
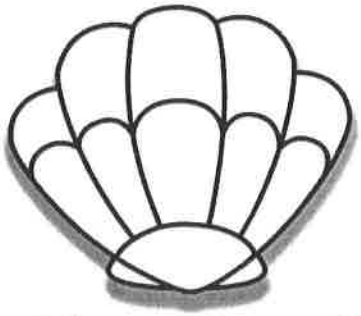 ch wh sh	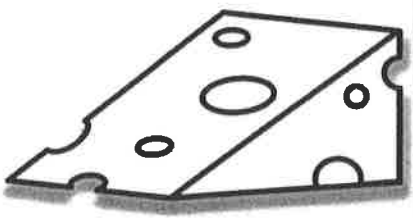 ch wh sh	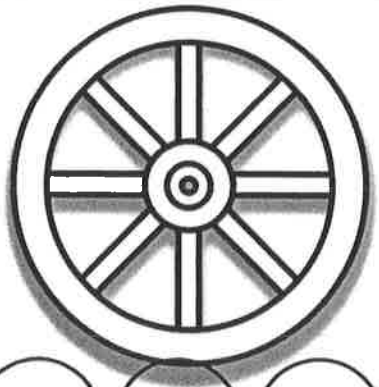 ch wh sh
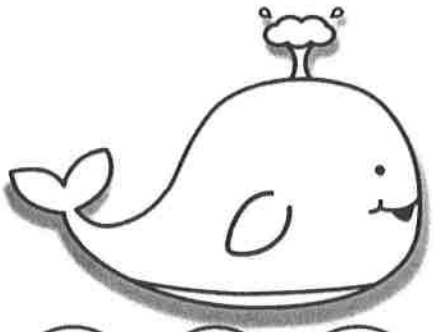 ch wh sh	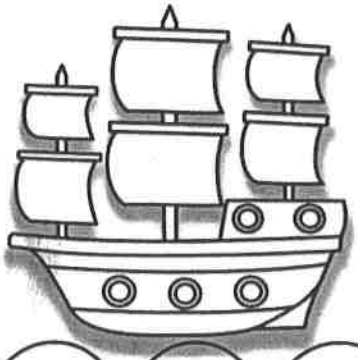 ch wh sh	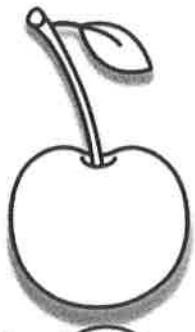 ch wh sh

Spring Day 24 Name_____

COUNTING BY 5

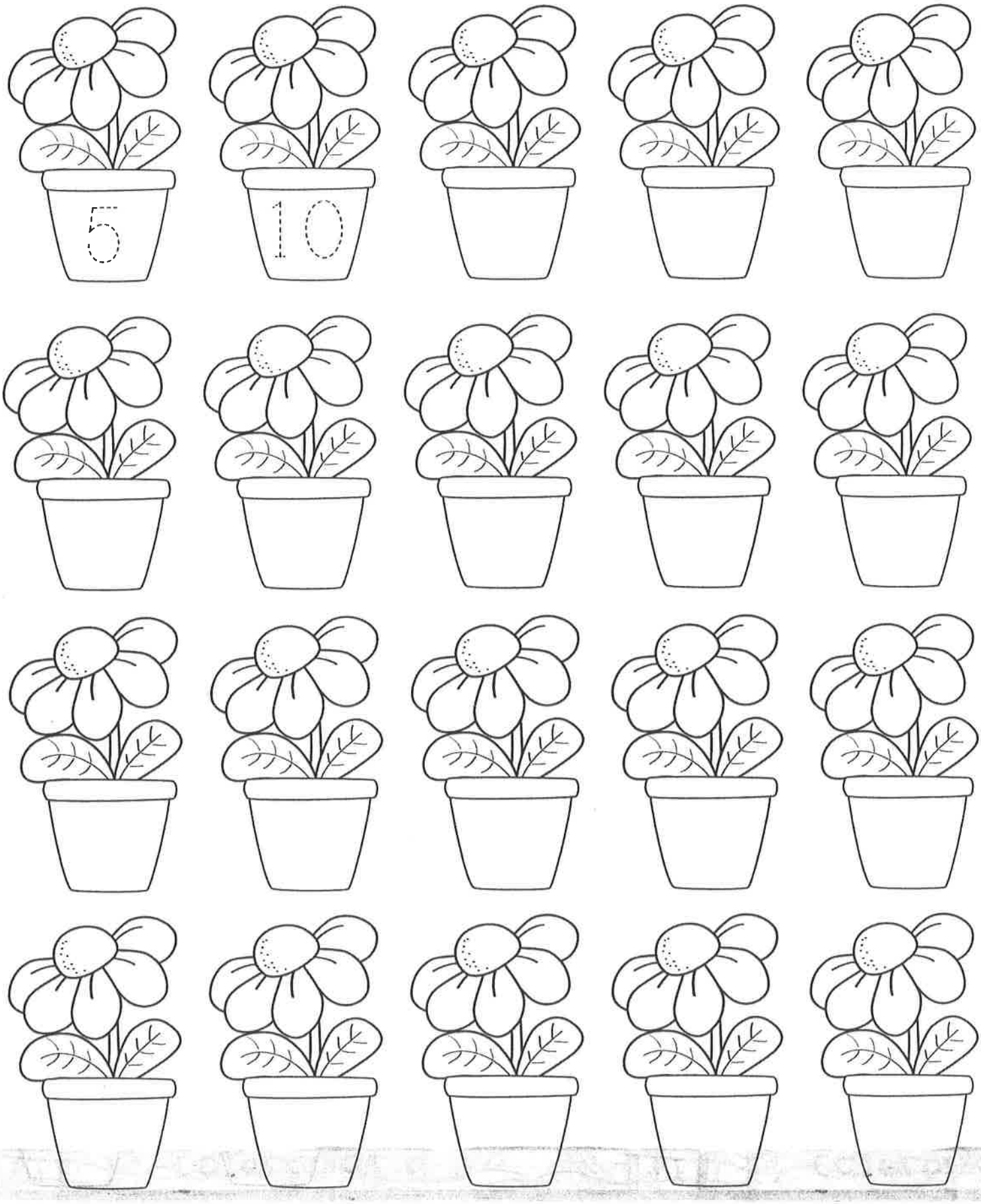

Count the flower petals by 5s. Write the numbers. Color.

Day 24 Name_____

Insect Addition

Solve. Add the butterflies and ladybugs.

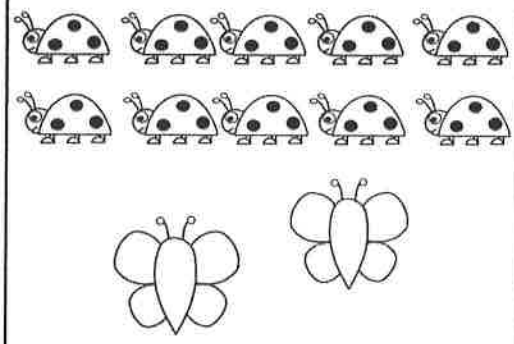

10 + 2 = ___

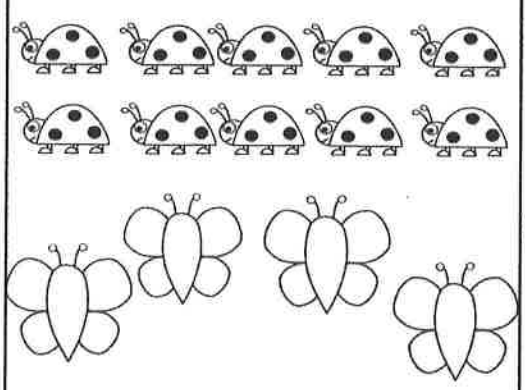

10 + 4 = ___

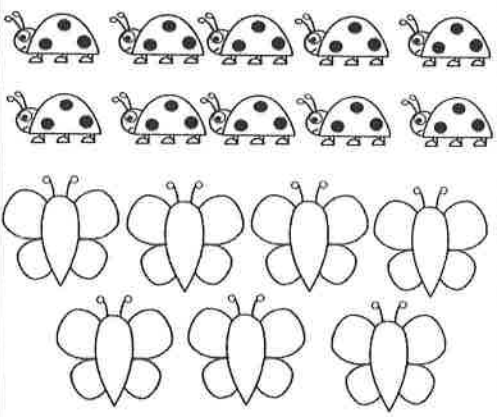

10 + 7 = ___

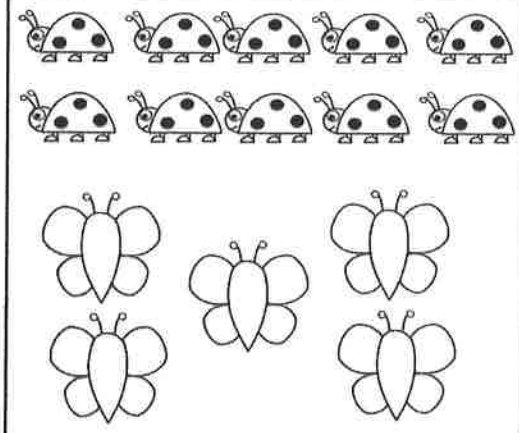

10 + 5 = ___

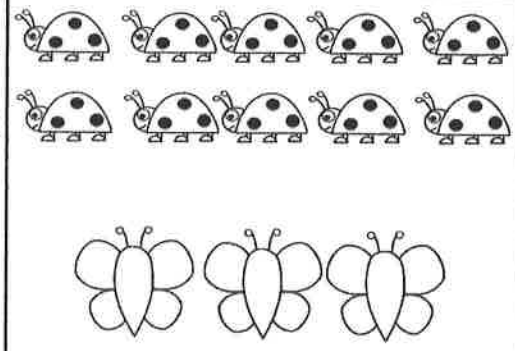

10 + 3 = ___

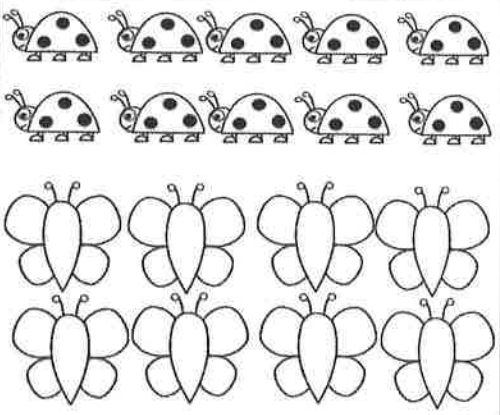

10 + 8 = ___

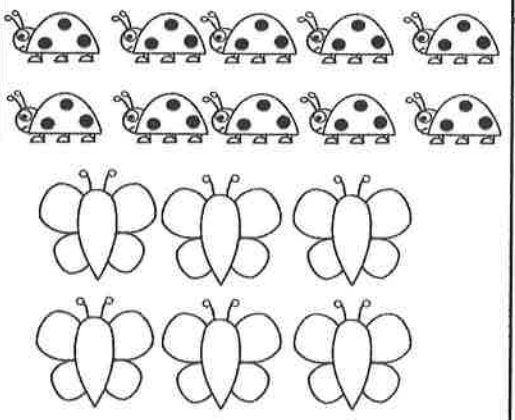

10 + 6 = ___

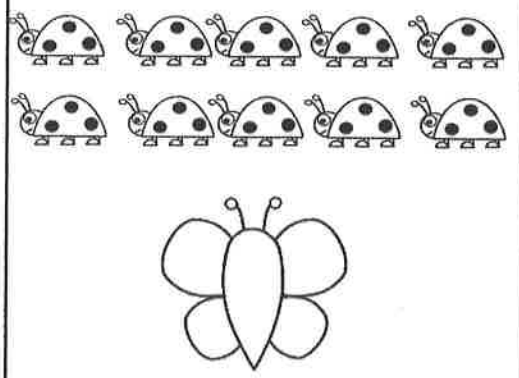

10 + 1 = ___

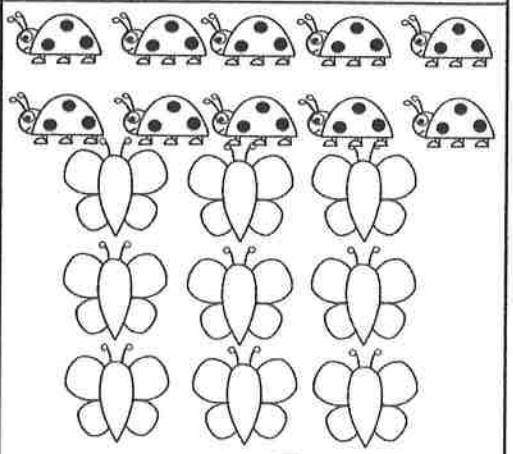

10 + 9 = ___

© Kool Kinder

Day 19

DOCTOR

-Use adjectives to describe-

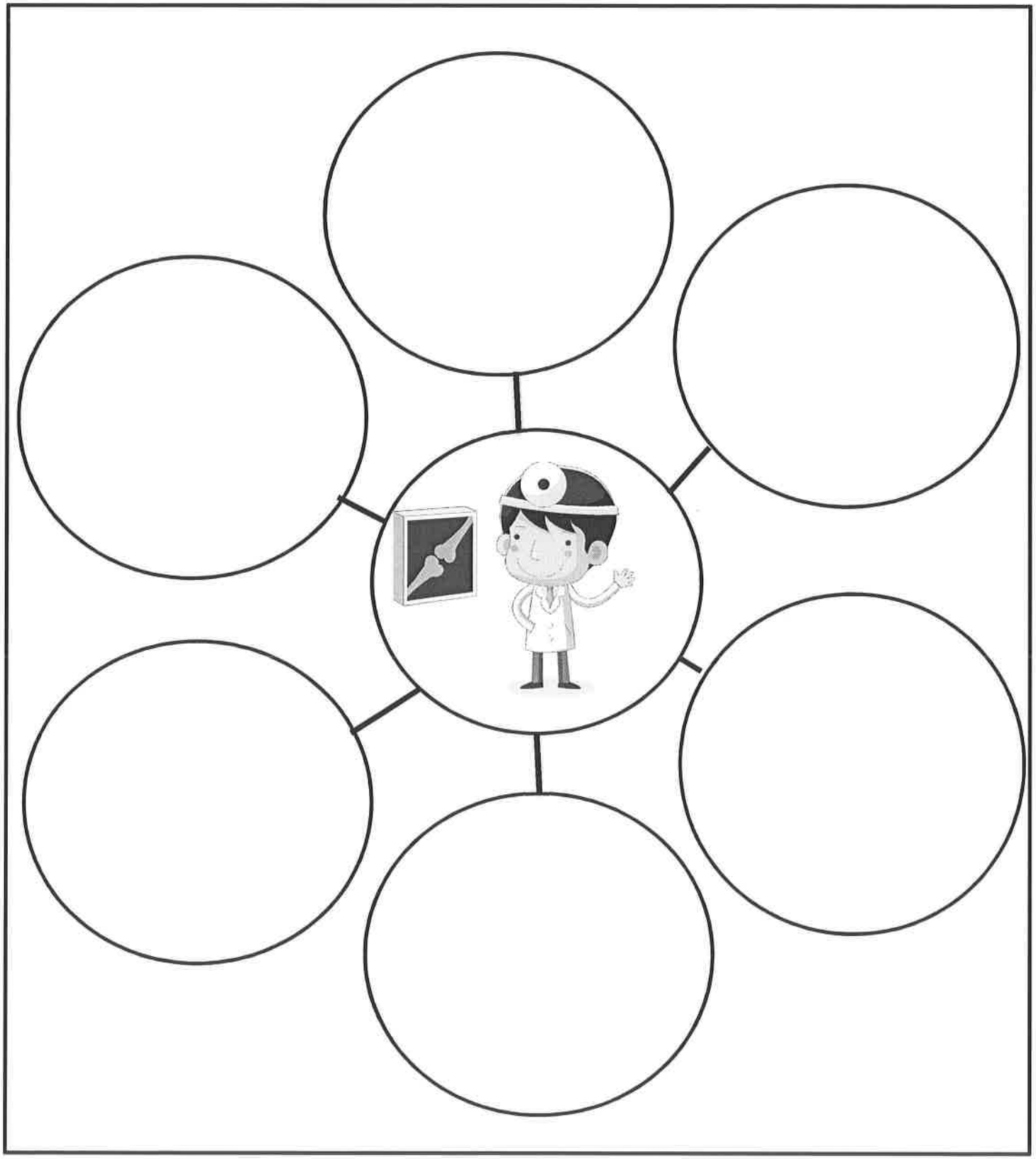

Kindergarten

NTI

Day 25

Day 25

I SPY fl

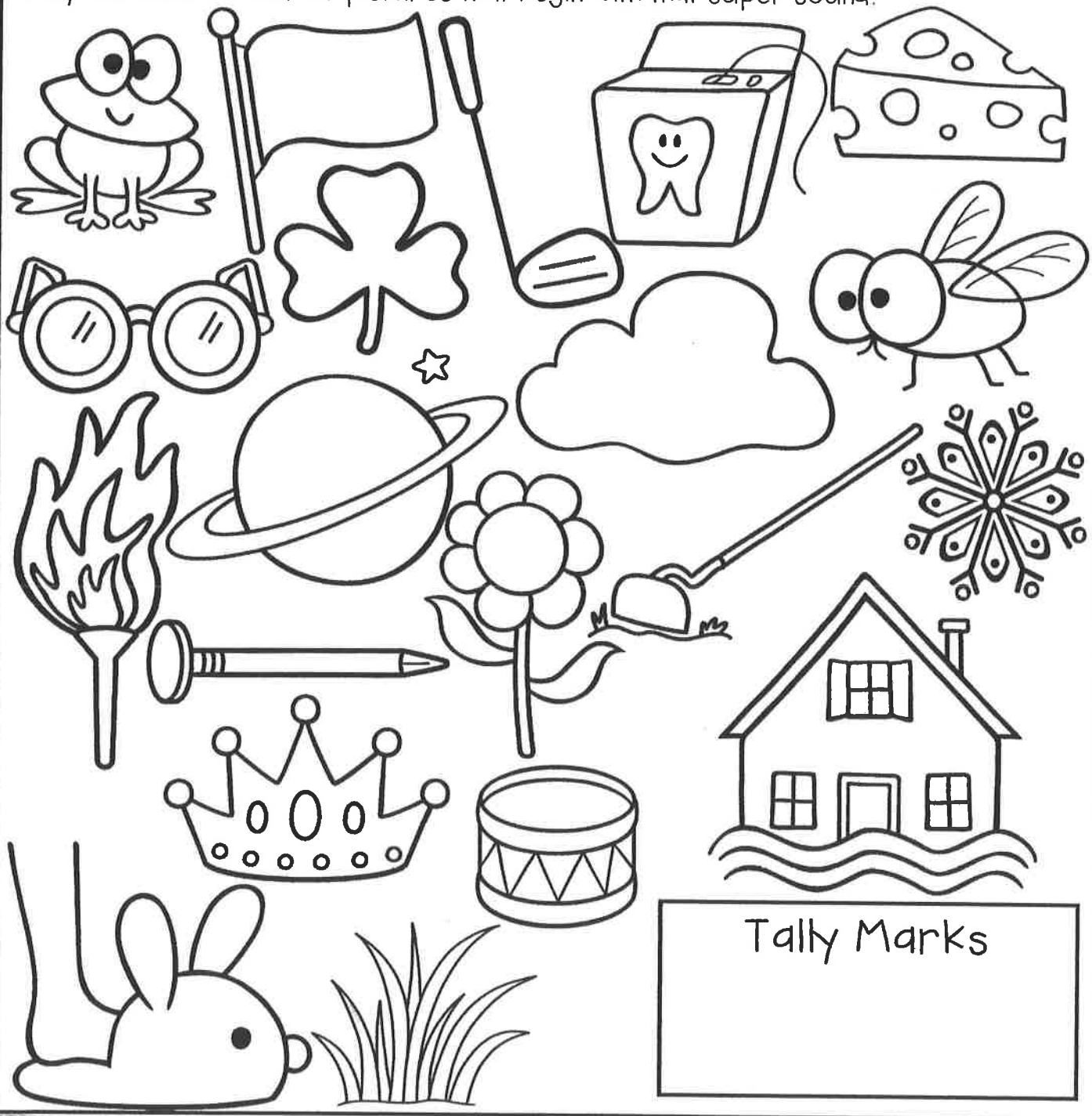

Color all the pictures that begin with the super sound inside the star.
Tally the total number of pictures that begin with that super sound.

Tally Marks

Andrea Knight ©2015

Day 25

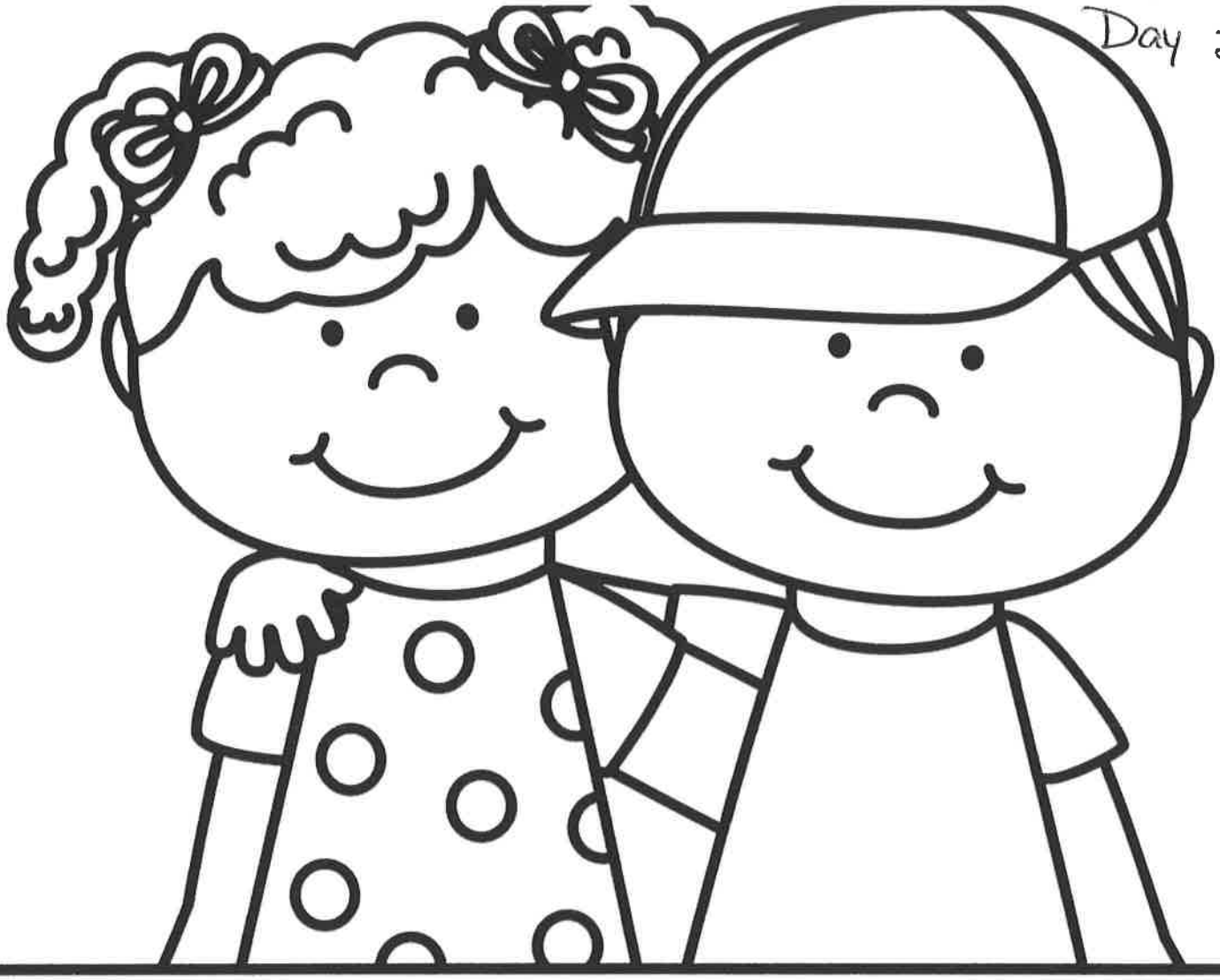

How to be a Friend

© Miss Giraffe

Name_____ Day 25

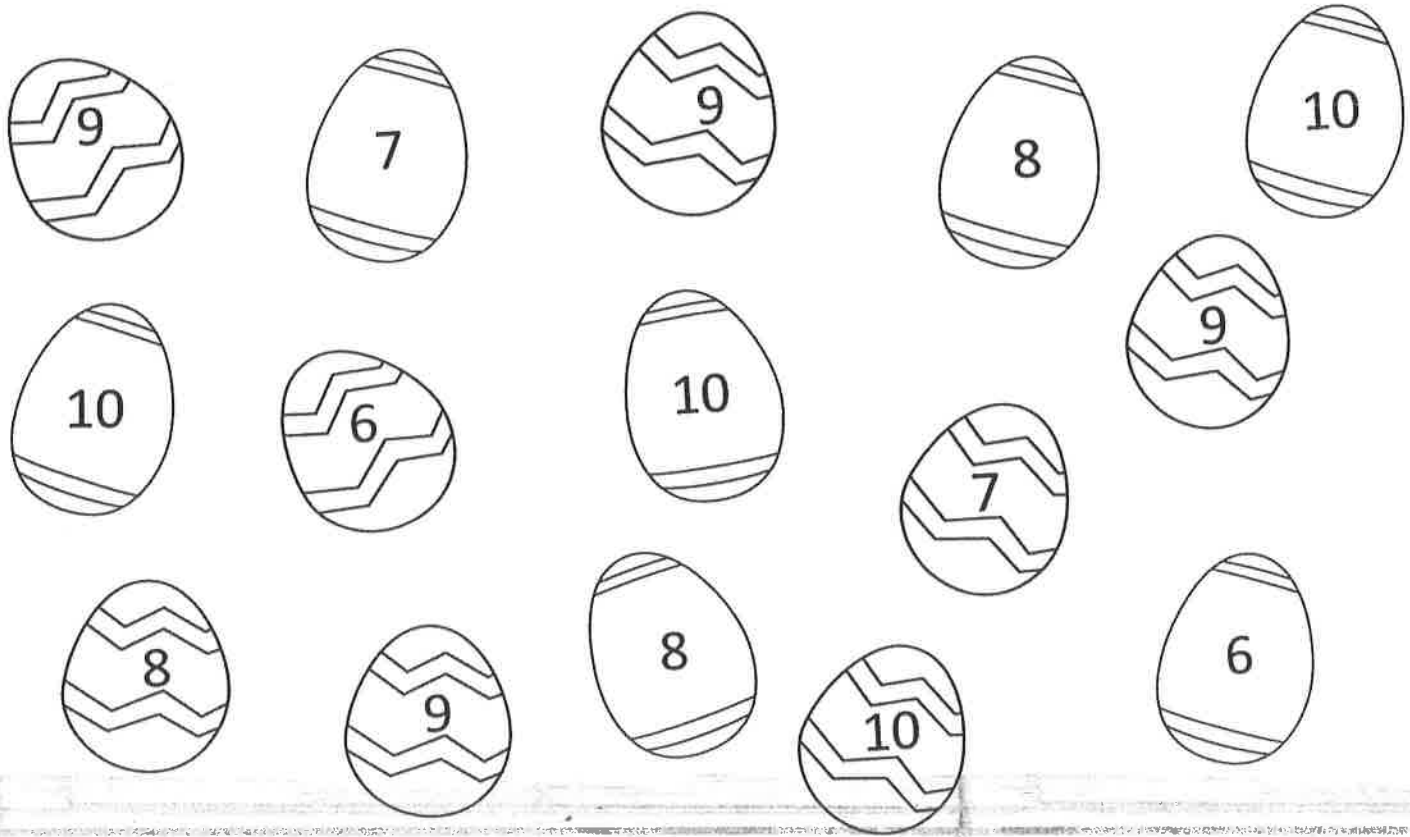

Find the sum, write the answers, and color the eggs.

Green	Blue	Purple
3+3= ☐	8+2= ☐	5+3= ☐
5+2= ☐	5+5= ☐	8+1= ☐
0+10= ☐	4+3= ☐	4+4= ☐
3+5= ☐	3+6= ☐	7+3= ☐
7+2= ☐	4+5= ☐	1+5= ☐

©Mrs. Vanessa Wong 2014

Name: _____ Day 25

wheelbarrow subtraction

Solve the math problem on each flower. Color the flower(s) if the answer matches the number on the wheelbarrow of the row.

6	8-4	6-2	7-1	7-3
3	7-4	8-2	4-1	5-3
4	9-3	5-2	6-2	9-2
2	7-5	8-6	10-4	9-6
5	9-4	6-3	8-1	9-5
7	8-2	9-2	10-2	7-1

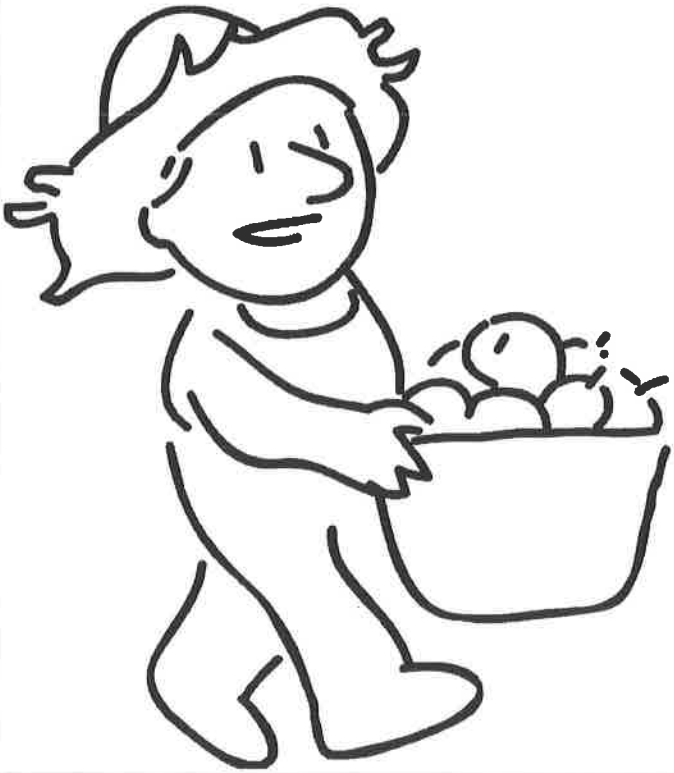

Farmers grow fruits & vegetables.

Draw a picture to match the sentence.

Kindergarten

NTI

Day 26

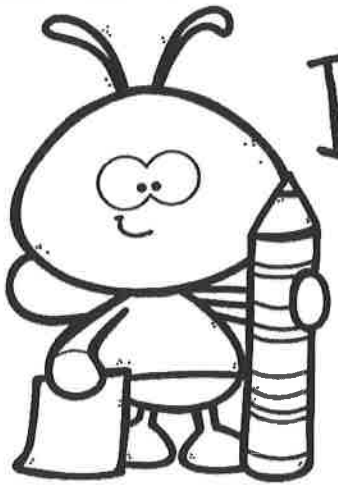

Name _____ Day 26

Blends Matching

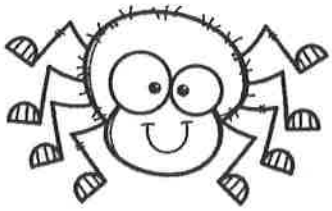

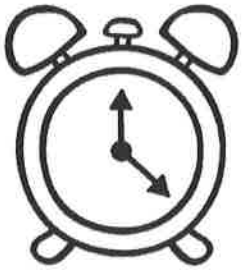

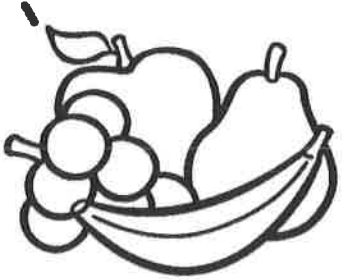

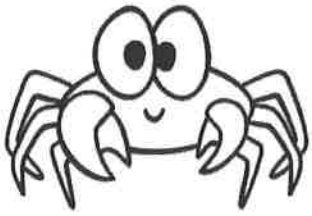

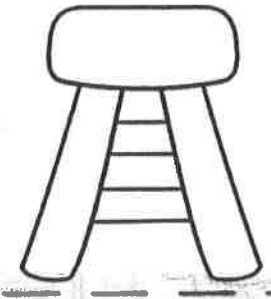

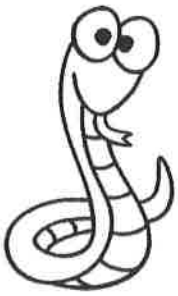

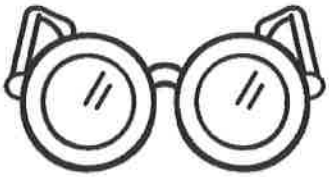

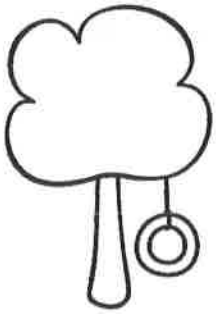

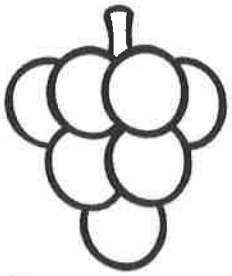

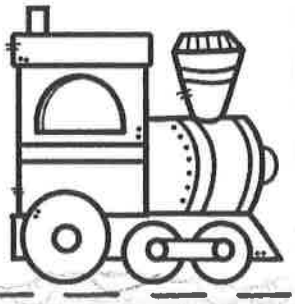

Directions: Draw a line from each picture to the correct beginning blend.

fr

cr

cl

st

sp

gl

gr

sn

tr

sw

A Planning Playtime product. © 2018 by Amy Nielson. All rights reserved.

Name _____ Day 26 Date _____

Consonant blends

Complete the words with br or tr

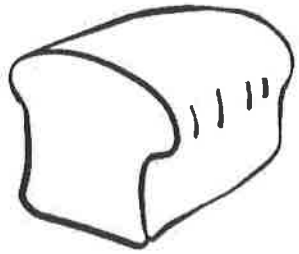

___ead

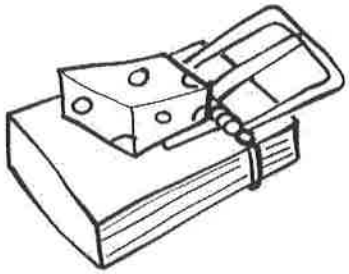

___ap

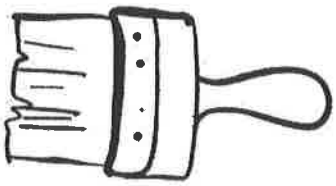

___ush

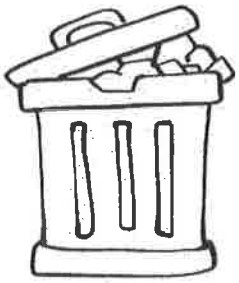

___ash

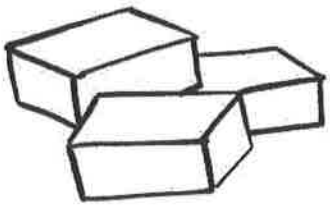

___icks

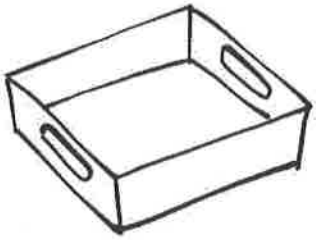

___ay

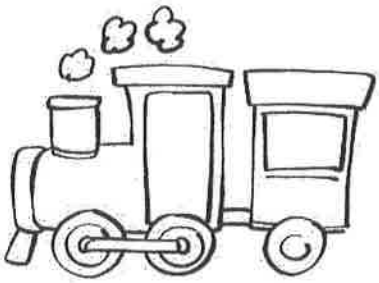

___ain

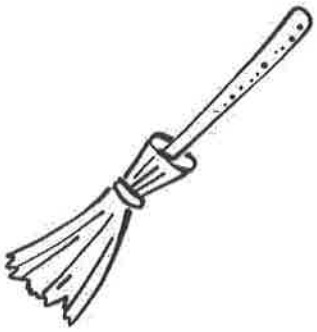

___oom

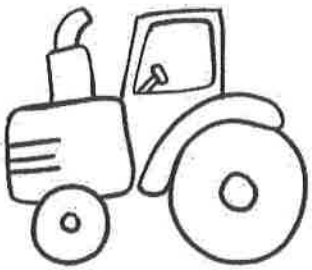

___actor

Name: _____ Day 26

Count how many objects in each box. Label your counting and double check your work. Write the number in the box.

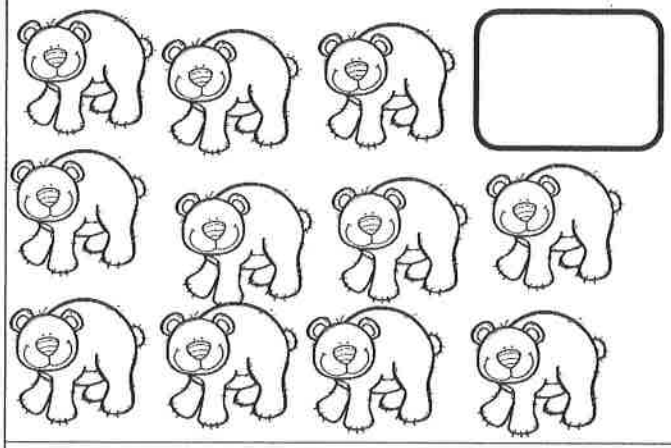

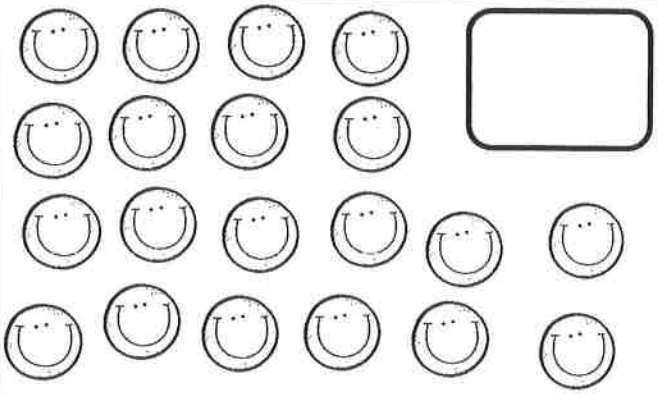

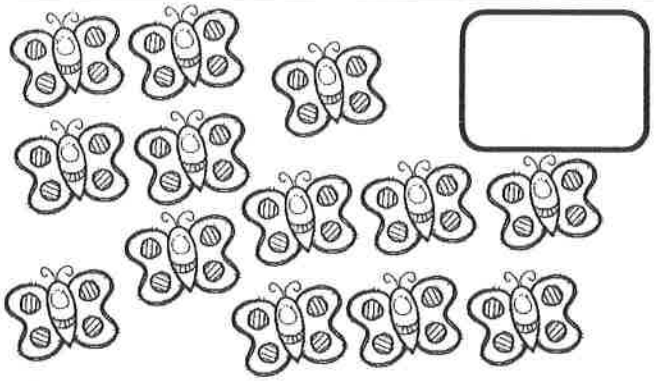

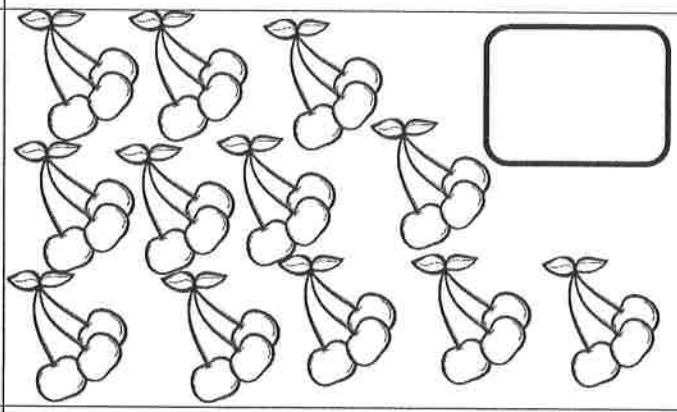

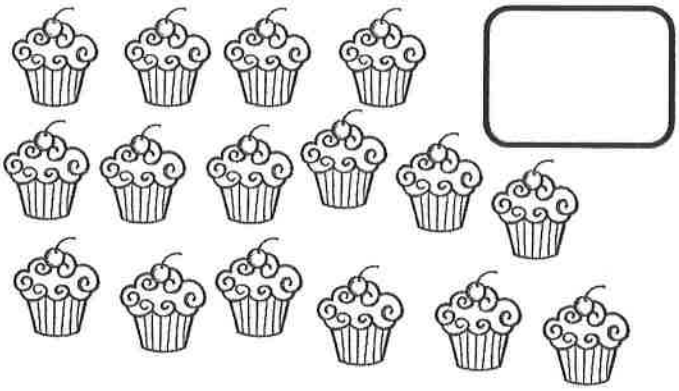

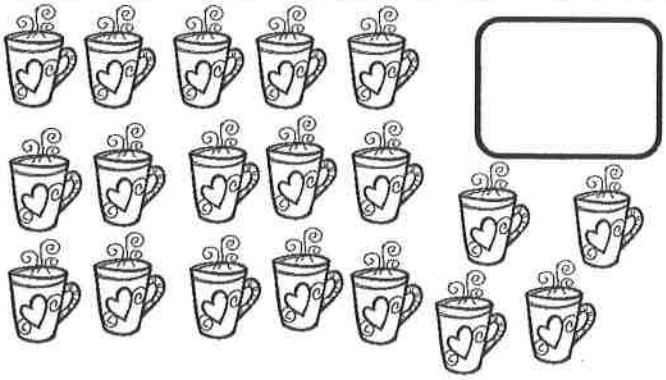

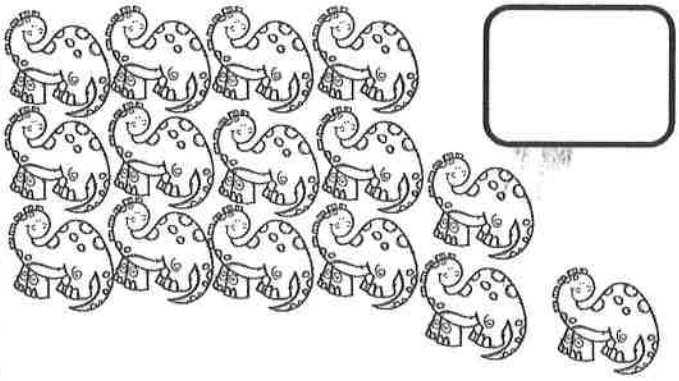

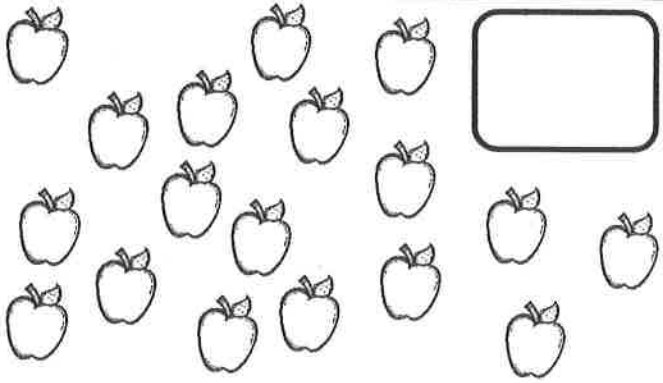

Name _____ Day 26

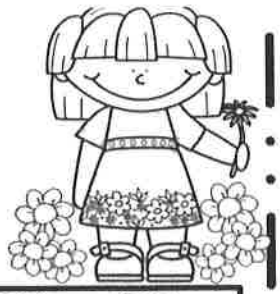

Subtract. Use the pictures for help.

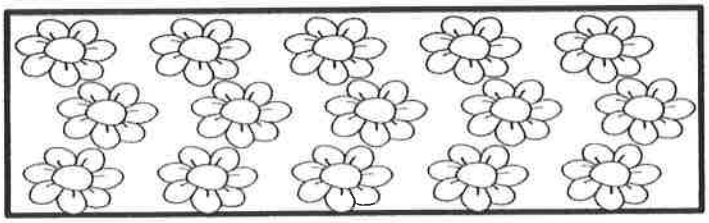

15 − 5 = ☐

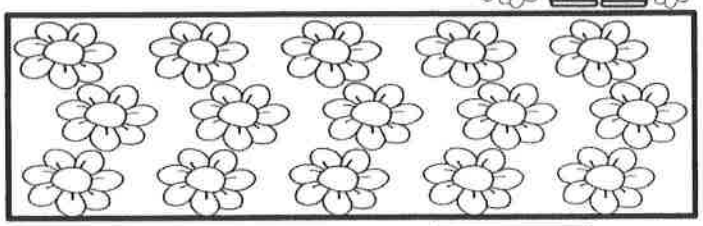

15 − 9 = ☐

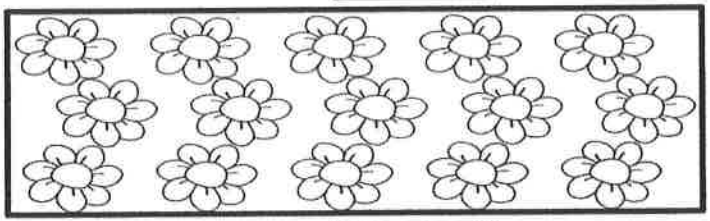

15 − 2 = ☐

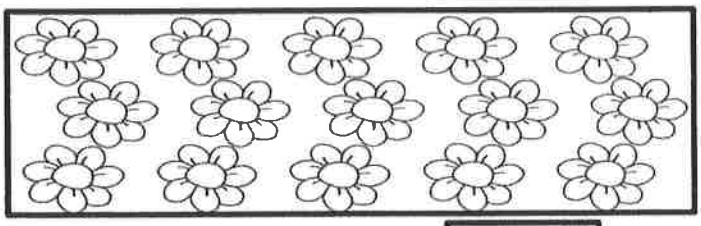

15 − 4 = ☐

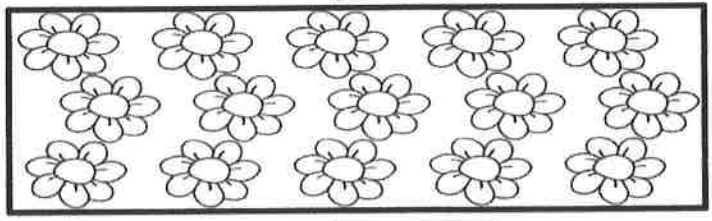

15 − 8 = ☐

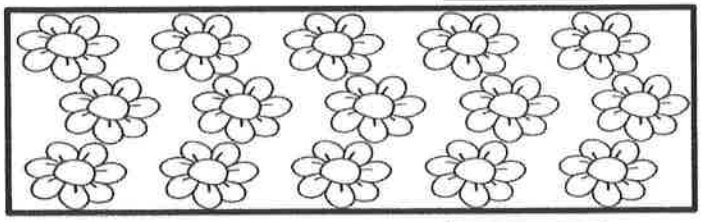

15 − 10 = ☐

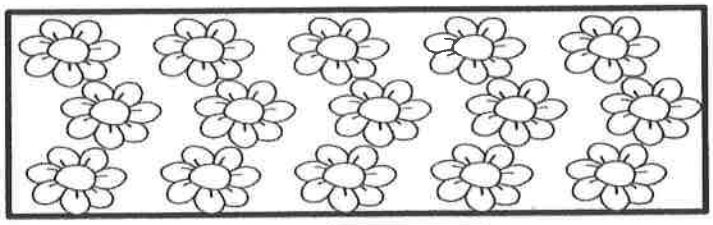

15 − 3 = ☐

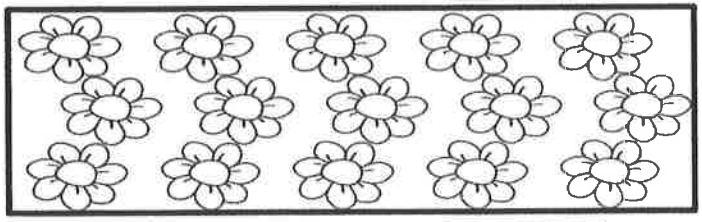

15 − 12 = ☐

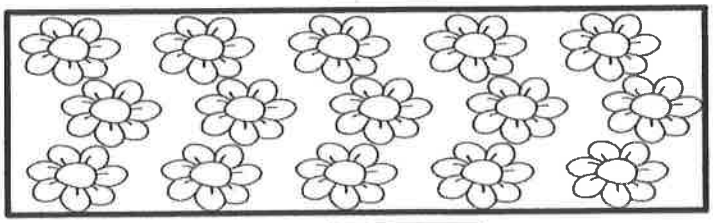

15 − 1 = ☐

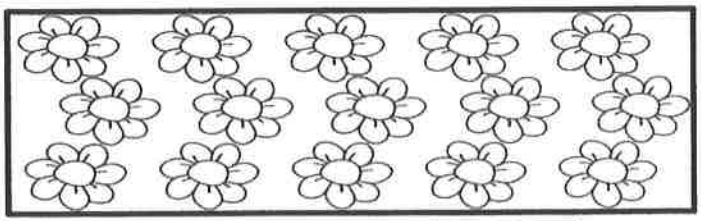

15 − 14 = ☐

Day 26

FIREFIGHTER

-Use adjectives to describe-

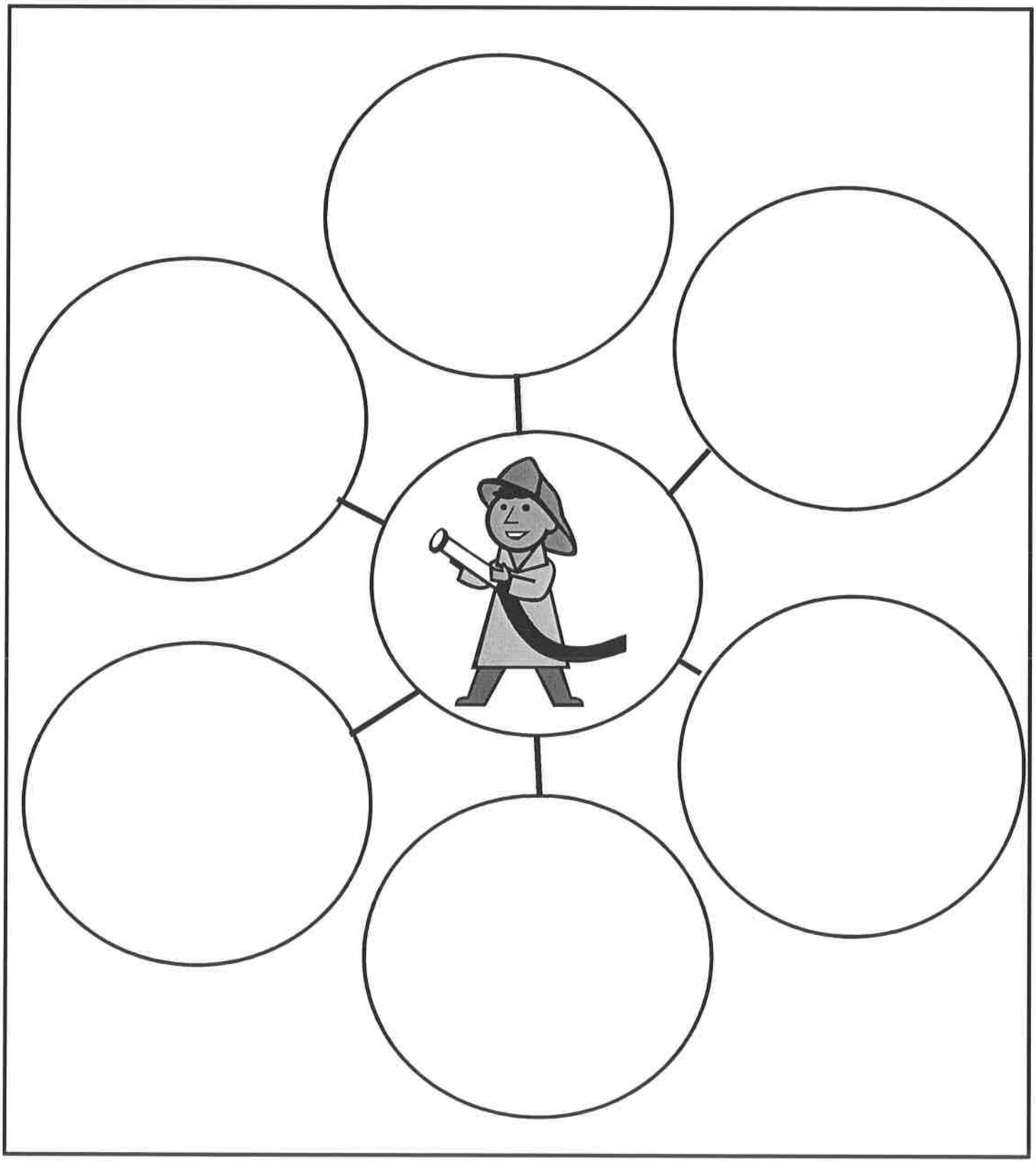

Kindergarten

NTI

Day 27

Day 27

I SPY pl

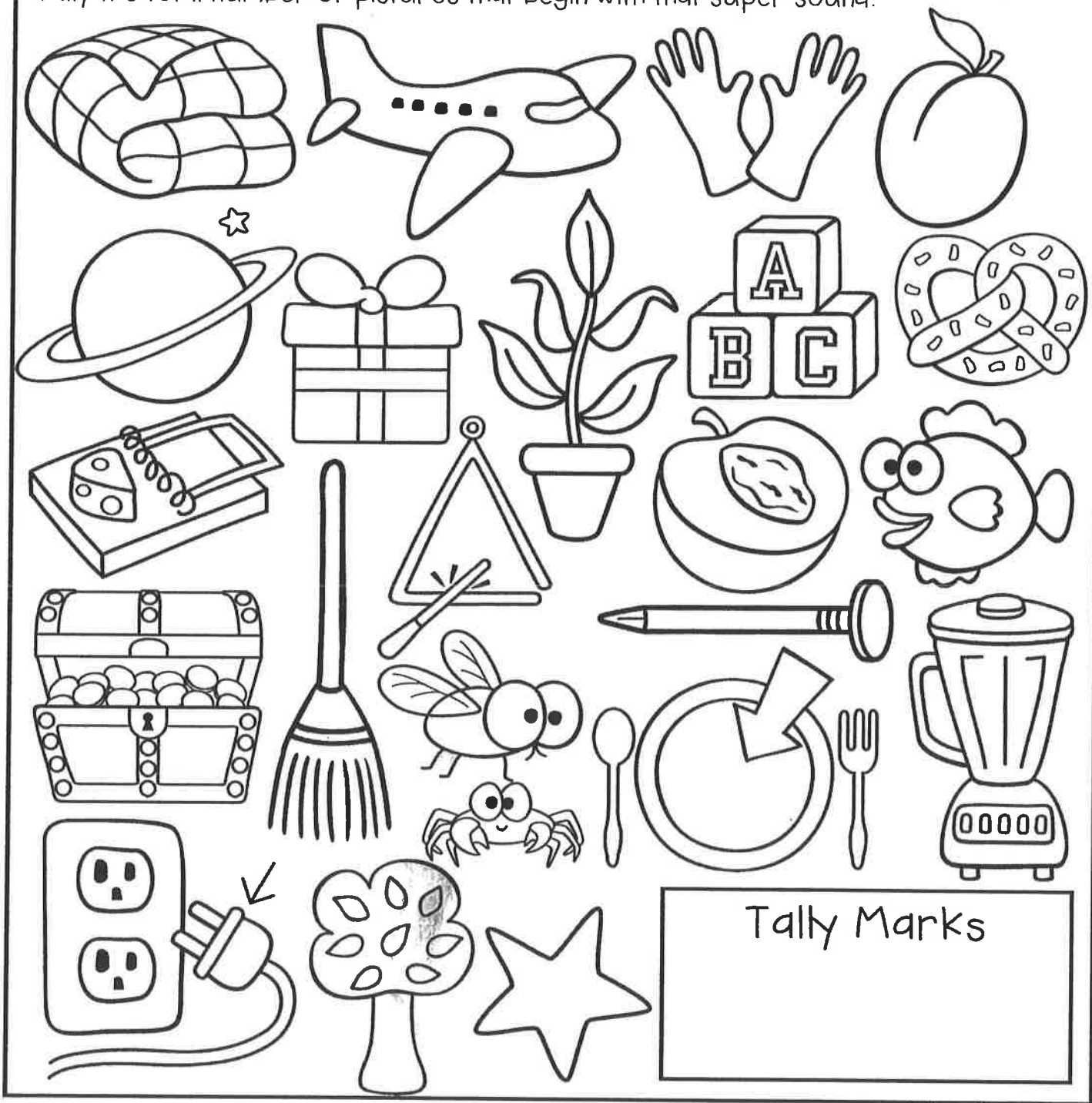

Color all the pictures that <u>begin</u> with the super sound inside the star.
Tally the total number of pictures that begin with that super sound.

Tally Marks

Andrea Knight ©2015

Day 27

I SPY fr

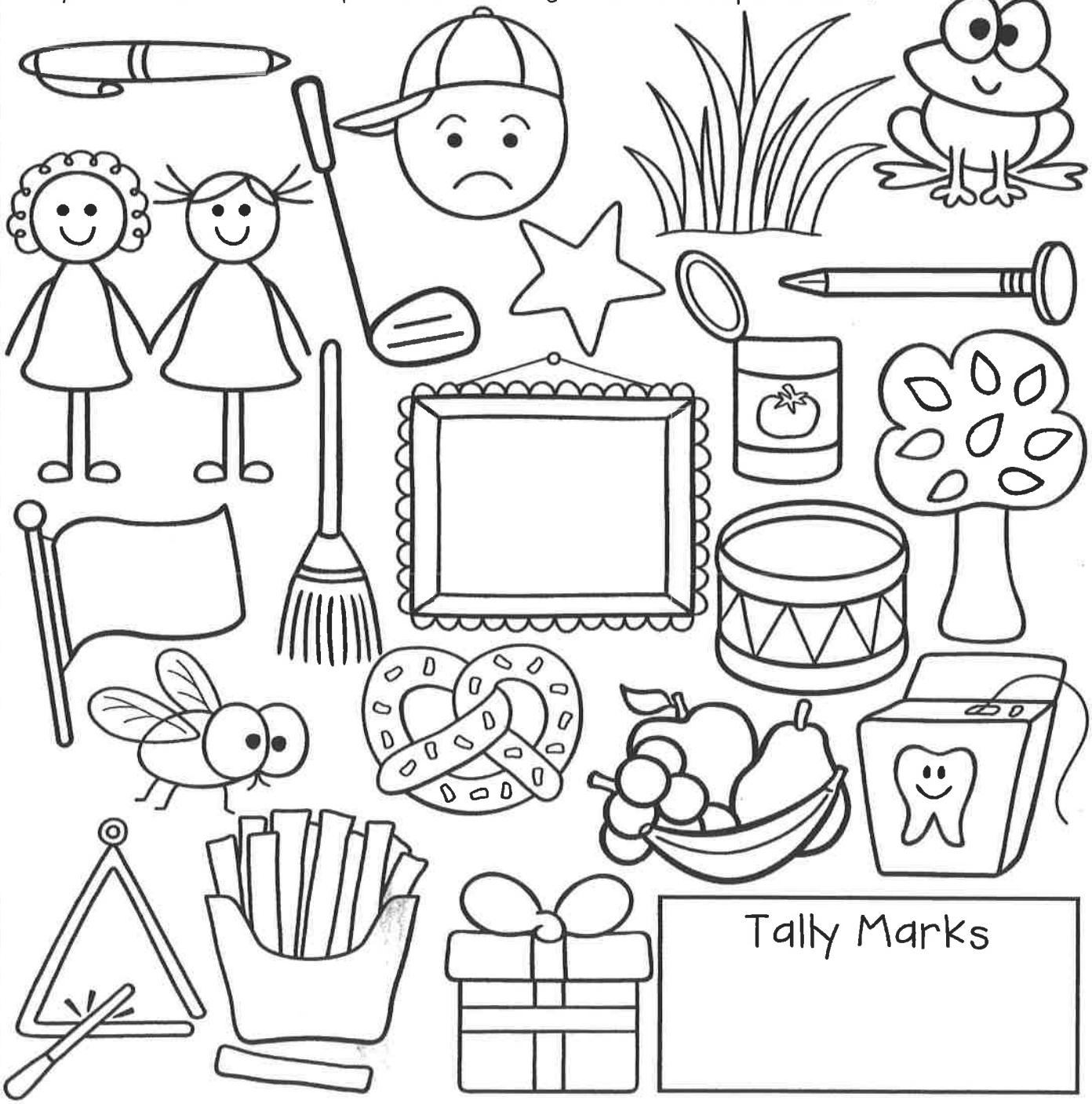

Color all the pictures that <u>begin</u> with the super sound inside the star.
Tally the total number of pictures that begin with that super sound.

Tally Marks

Andrea Knight ©2015

Name: _____ Day 27

Word Problem

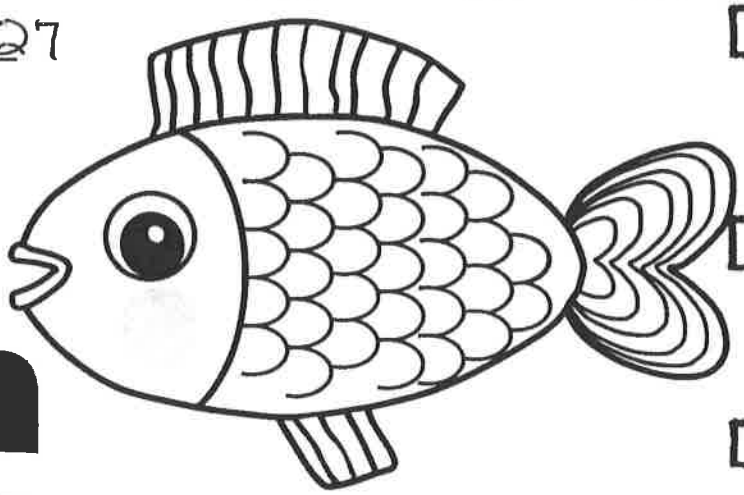

Read it:

There were 3 fish swimming in the sea and then another 4 fish joined them. How many fish are there swimming altogether?

Draw it:

Answer it:

Tornado Teens

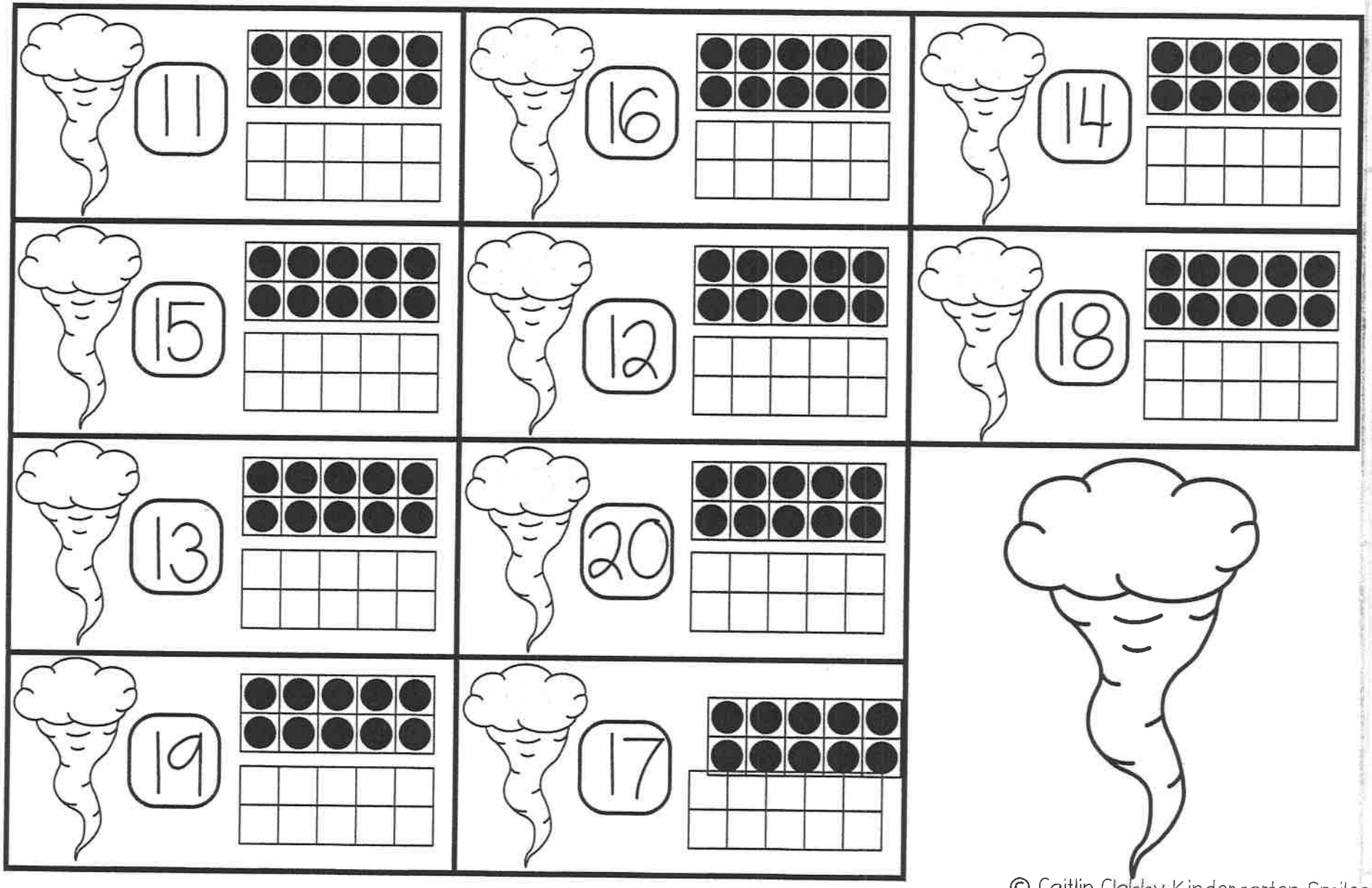

Name _____ Day 27

Read the number on the tornado. Then, fill in the ten frame to match.

© Caitlin Clabby Kindergarten Smiles

Label the Plant

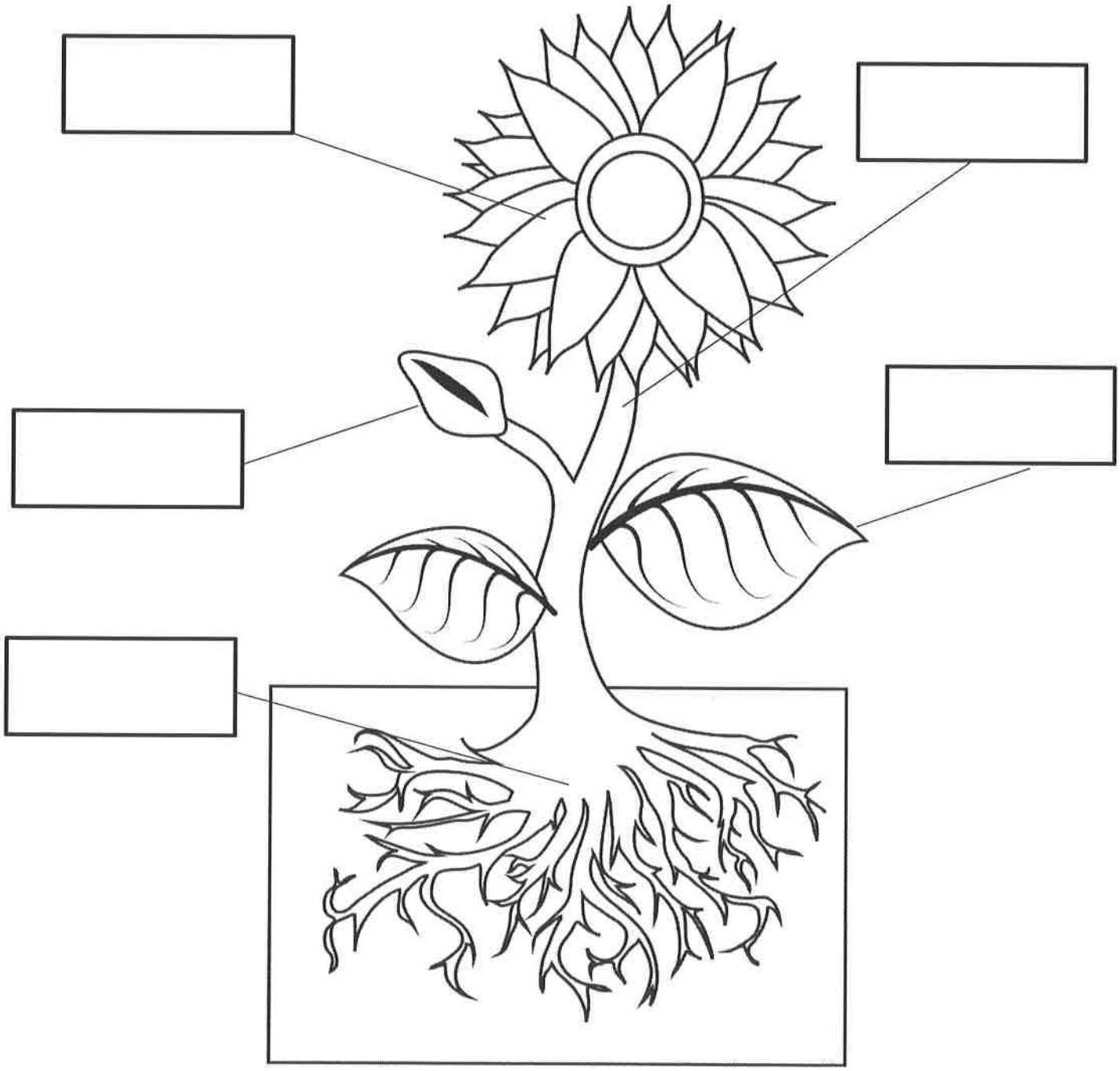

Directions: Use words from the bank to label the parts of the plant.
Color the diagram when you are finished!

Name: _____

Word Bank: roots, stem, leaves, flower, bud

Kindergarten

NTI

Day 28

Day 28

I SPY cl

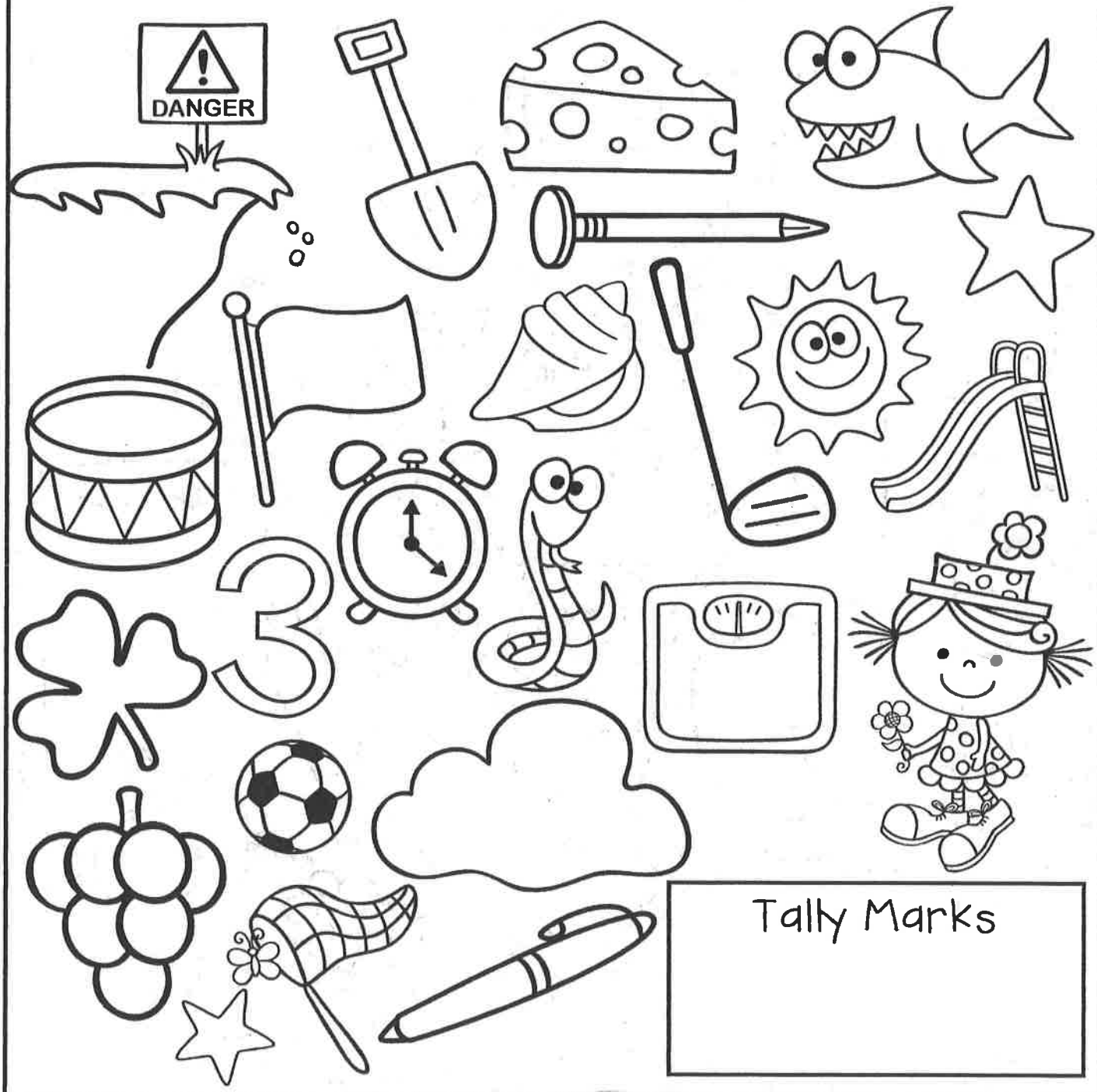

Color all the pictures that begin with the super sound inside the star.
Tally the total number of pictures that begin with that super sound.

Tally Marks

Andrea Knight ©2015

Name: Day 28

Word Problem

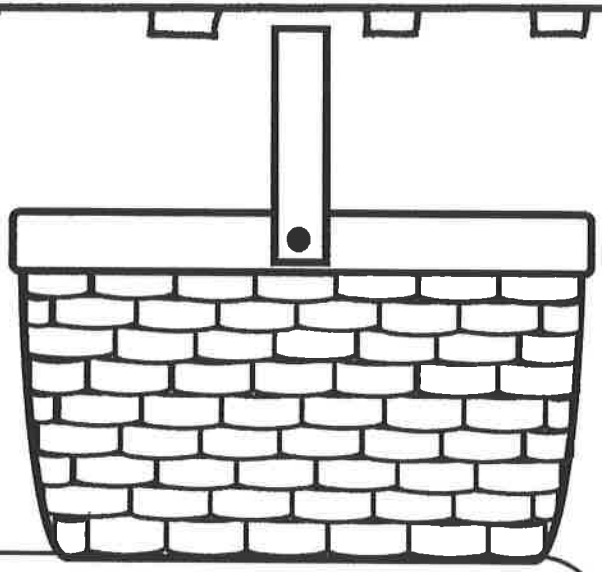

Read it:

There were 3 apples, 2 bananas and 1 orange in the basket. How many things were in the basket altogether?

Draw it:

Answer it:

Name: Day 28

Fill in the tens frames. Double check your answers

17

20

11

15

19

13

16

18

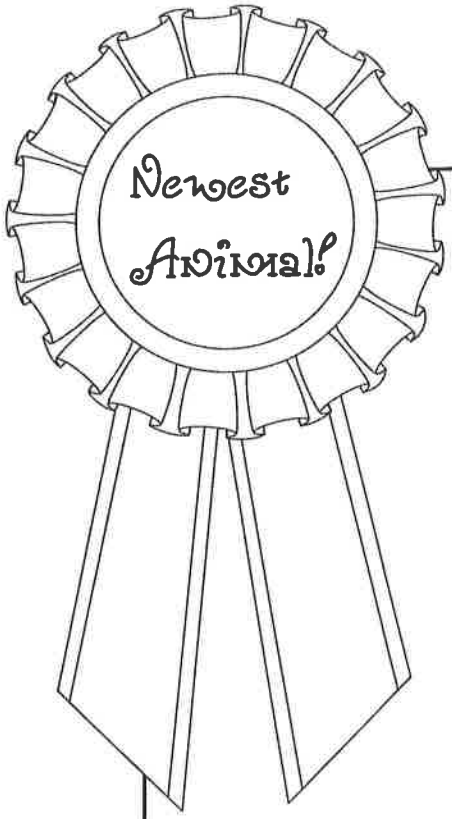

Introducing the...

_____!

animal facts!

It gets food with its _____

It keeps safe with its _____

It enjoys living in the _____

Discovered by:

_____

Kindergarten

NTI

Day 29

Day 29

I SPY dr

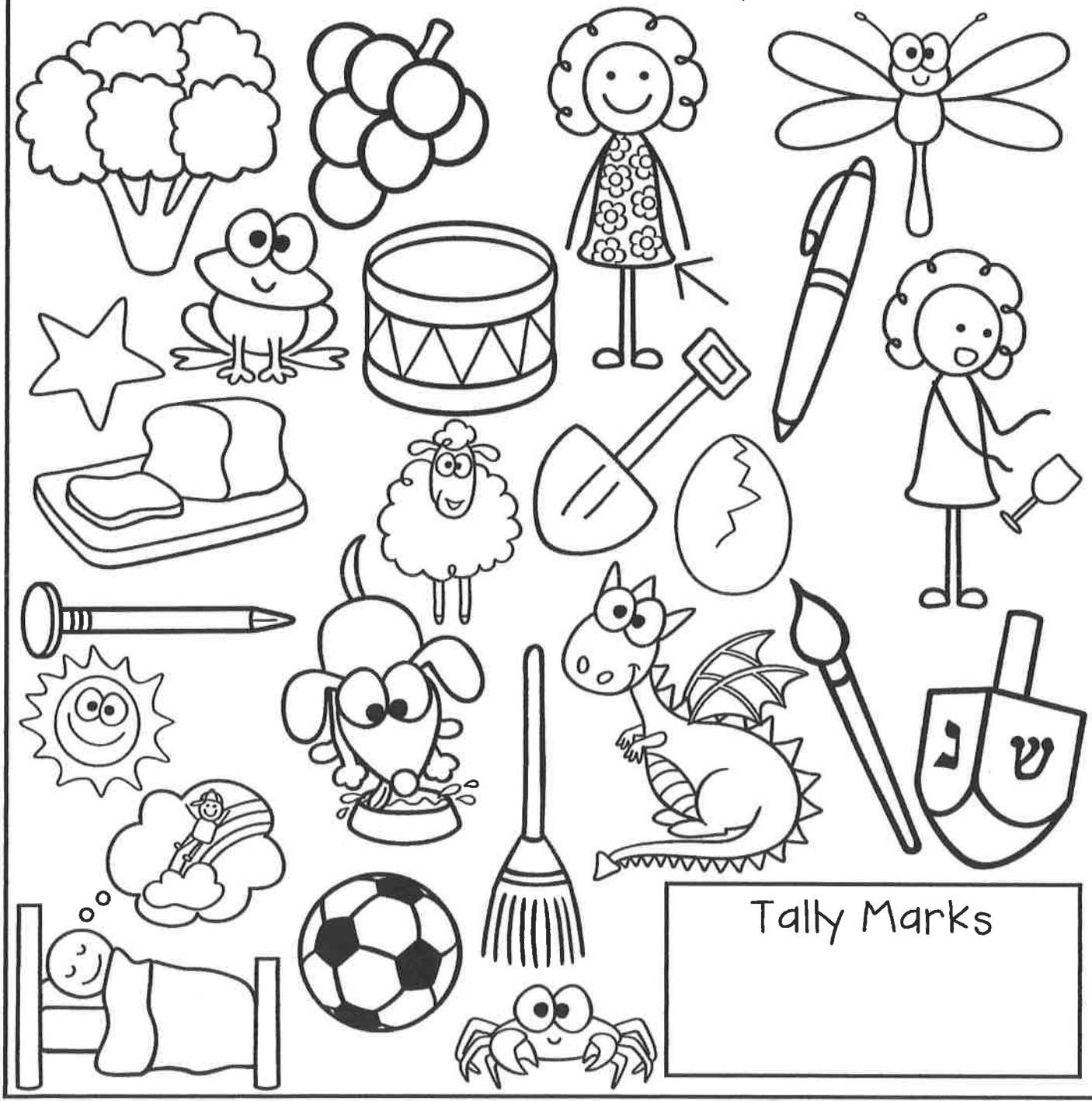

Color all the pictures that begin with the super sound inside the star.
Tally the total number of pictures that begin with that super sound.

Tally Marks

Andrea Knight ©2015

Name _____ Day 29 Date _____

Consonant blends

Complete the words with st or sn

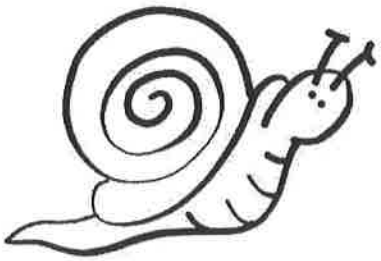

___ail

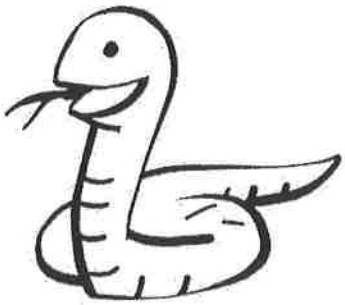

___ake

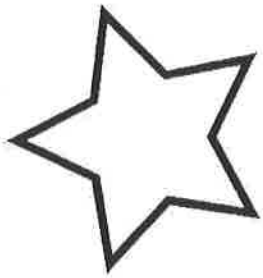

___ar

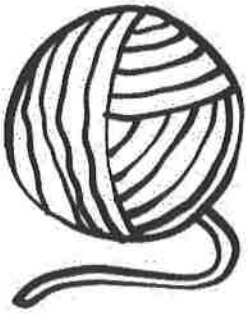

___ring

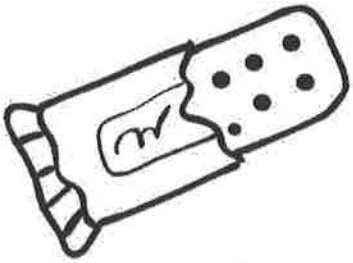

___ack

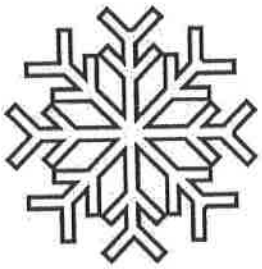

___ow

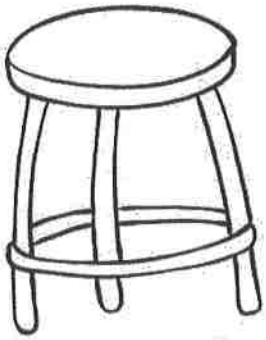

___ool

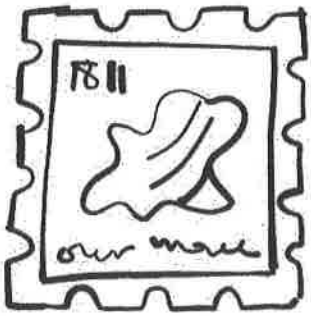

___amp

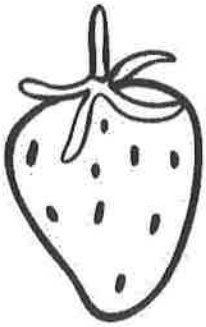

___rawberry

Name: _____ Day 29

Word Problem

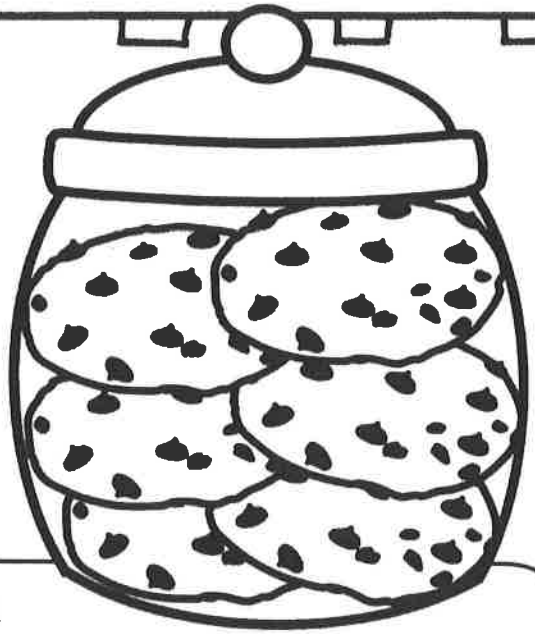

Read it:

There were 6 cookies in the jar but then Ben ate 3 of the cookies. How many cookies are left in the jar?

Draw it:

Answer it:

Name Day 29 Date

The Clock

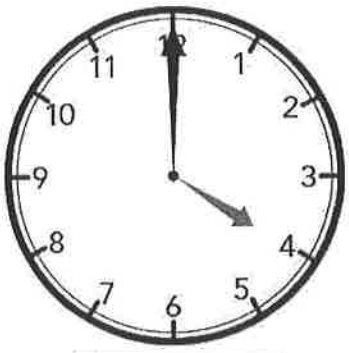

Write the time below the clock.

4:00

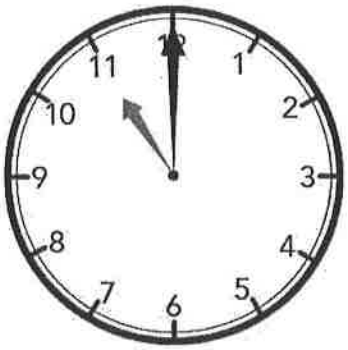

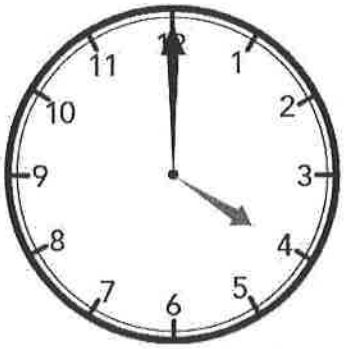

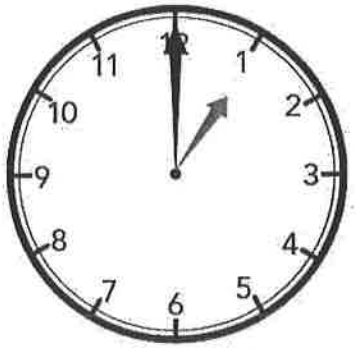

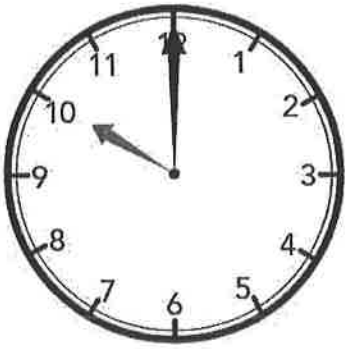

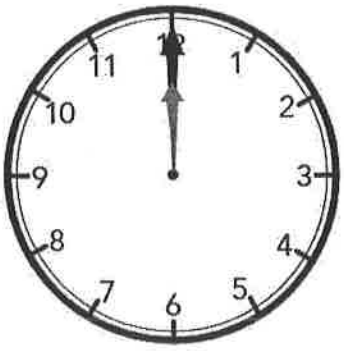

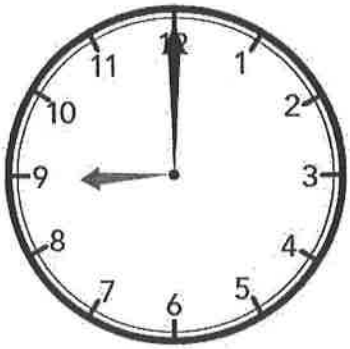

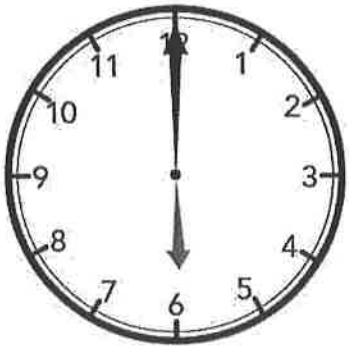

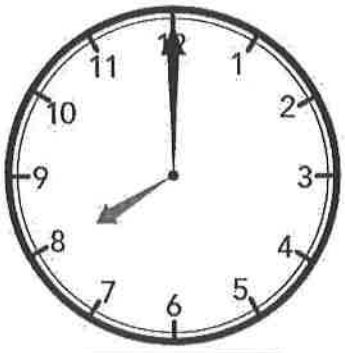

Name:_____ Day 29

What is a Force?

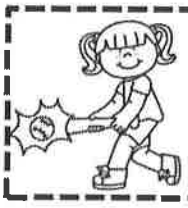

Push	Pull

Hitting a ball.

Picking up a book

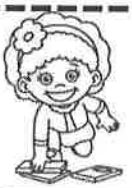

Kicking a ball

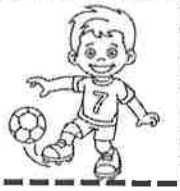

skateboarding

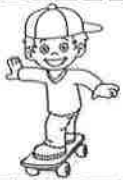

Carrying bags.

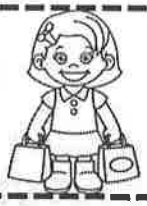

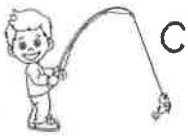

Catching a fish

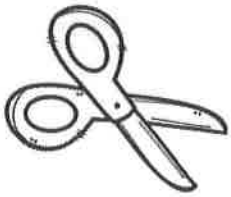

Throwing a ball

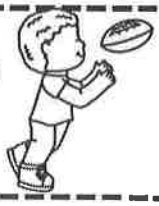

Hugging

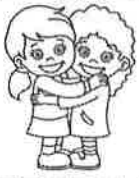

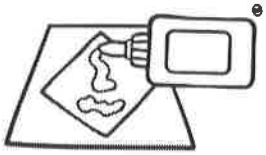

© 2017 Silviya Murphy, Eye-Popping-Fun-Resources

Kindergarten

NTI

Day 30

Name _____ Day 30

Sunny Spelling

Look at the picture and spell the CCVC word in the box.

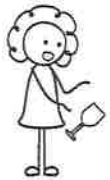		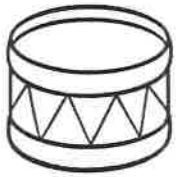	
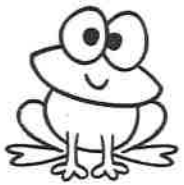		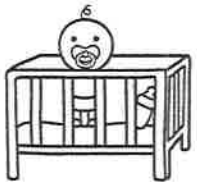	
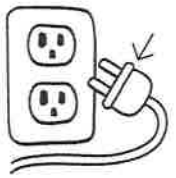		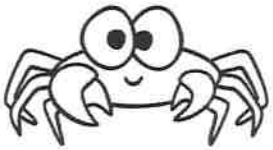	
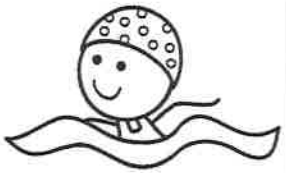		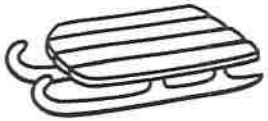	
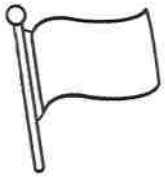		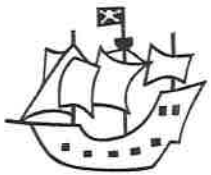	

© Caitlin Clabby Kindergarten Smiles

Name _____ Day 30

Digraphs Matching

Directions: Draw a line from each picture to the correct beginning digraph.

ph	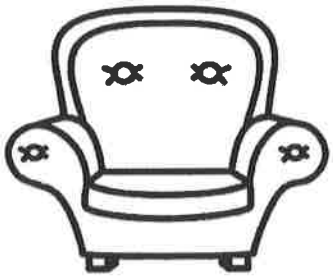	ch	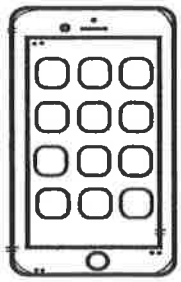
wh	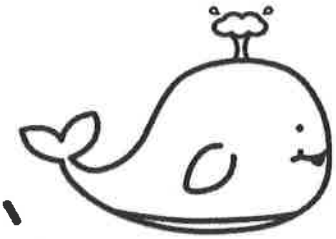	ph	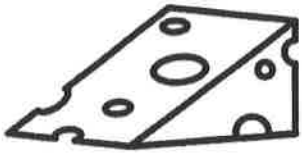
th	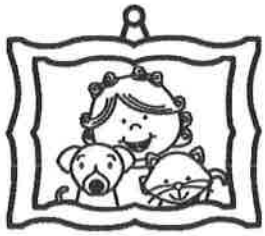	sh	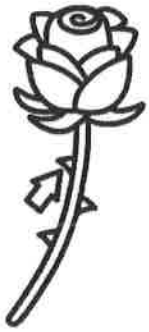
ch	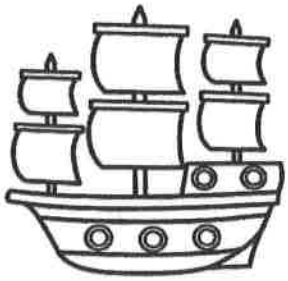	th	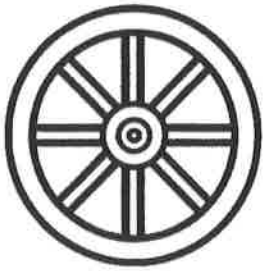
sh	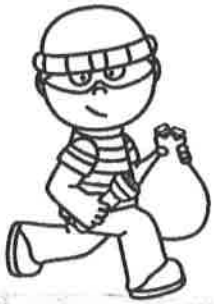	wh	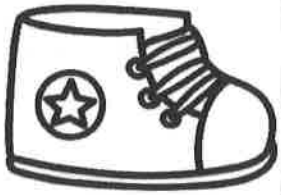

A Planning Playtime product. © 2018 by Amy Nielson. All rights reserved.

Name: _____ Day 30

Word Problem

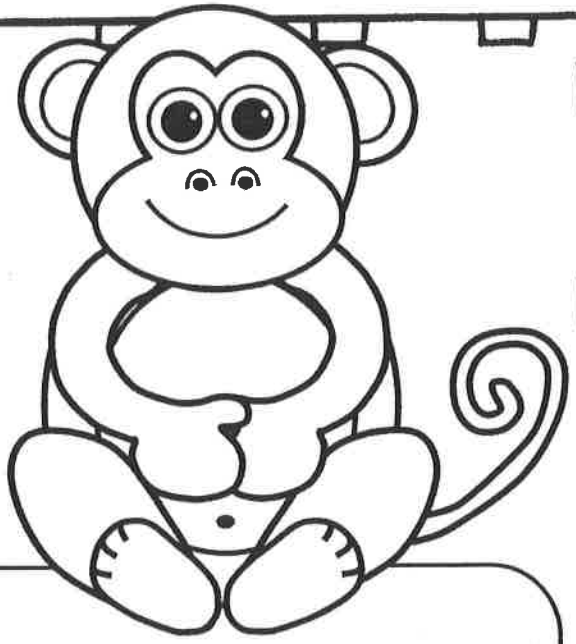

Read it:

The monkey had 8 bananas. It ate 2 bananas in the morning and 2 bananas in the afternoon. How many bananas does it have left?

Draw it:

Answer it:

Name: Day 30

Mixed Addition and Subtraction

5 - 3 = ___	2 + 2 = ___	1 + 1 = ___
2 + 3 = ___	5 - 5 = ___	4 - 4 = ___
2 - 1 = ___	5 - 3 = ___	5 - 5 = ___
5 - 4 = ___	4 - 4 = ___	5 + 0 = ___
3 + 2 = ___	2 + 2 = ___	4 - 3 = ___
5 + 0 = ___	3 + 0 = ___	0 + 4 = ___
4 - 4 = ___	4 + 1 = ___	5 - 5 = ___
5 + 0 = ___	5 - 5 = ___	2 + 2 = ___
2 + 2 = ___	4 + 1 = ___	4 + 1 = ___
5 - 4 = ___	3 - 3 = ___	3 - 0 = ___

Copyright © 2015 Anne Gardner (Common Core Connection)

Day 50

Name: _____

I Can Identify Living Things

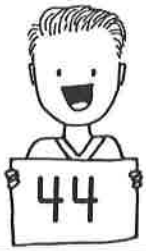

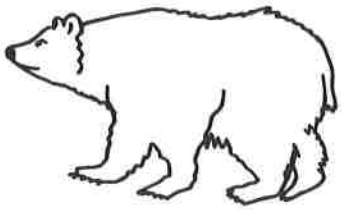

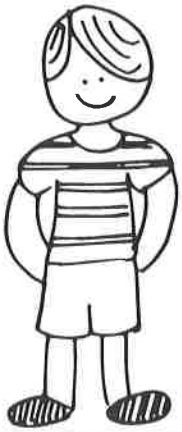

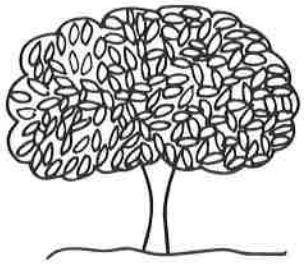

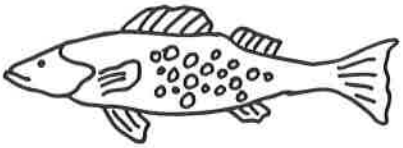

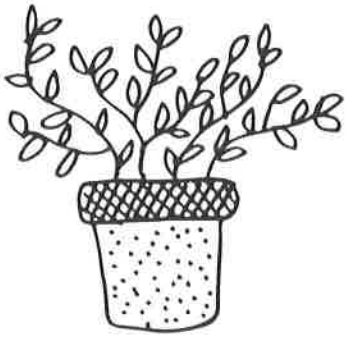

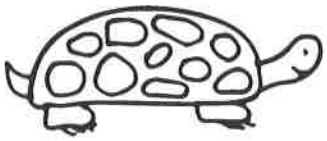

Directions: Label the drawing. Check each word as you use it. Then color the picture.

☑ check boxes when finished

☐ READ
☐ LABEL
☐ COLOR

© Melanie Ellsworth | Science Doodles 2015

☐ boy ☐ plant ☐ bear

☐ fish ☐ turtle ☐ tree